www.xtrapapers.com

AQA

Please write clearly in block capitals.

Centre number | | | | | | Candidate number | | | | |

Surname _____

Forename(s) _____

Candidate signature _____

Level 3 Certificate and Extended Certificate in Applied Science

KEY CONCEPTS IN SCIENCE

Unit Number: ASC1

Section A – ASC1/B (Biology)

Tuesday 23 January 2018 Morning

Time allowed: 1 hour 30 minutes
You are advised to spend approximately 30 minutes on this section.

Materials
For this paper you must have:
- a calculator
- formulae sheet.

Instructions
- Use black ink or black ball-point pen.
- Answer **all** questions in each section.
- You must answer the questions in the spaces provided.
- Do not write outside the box around each page or on blank pages.
- Do all rough work in this book. Cross through any work you do not want to be marked.

Information
- You will be provided with a copy of the formulae sheet.
- There are three sections in this paper:
  Section A – Biology **Section B** – Chemistry **Section C** – Physics.
- The marks for questions are shown in brackets.
- The maximum mark for this paper is 60 and the maximum mark for this section is 20.

Advice
Read each question carefully.

For Examiner's Use	
Examiner's Initials	
Question	Mark
1	
2	
3	
TOTAL	

www.xtrapapers.com

Do not write outside the box

Section A – Biology

Answer **all** questions in this section.

0 1 Photosynthesis is a process of carbon capture.

0 1 . 1 Name the **two** raw materials needed for photosynthesis in grass, and give the source for each raw material.

[2 marks]

Material 1 _____

Source _____

Material 2 _____

Source _____

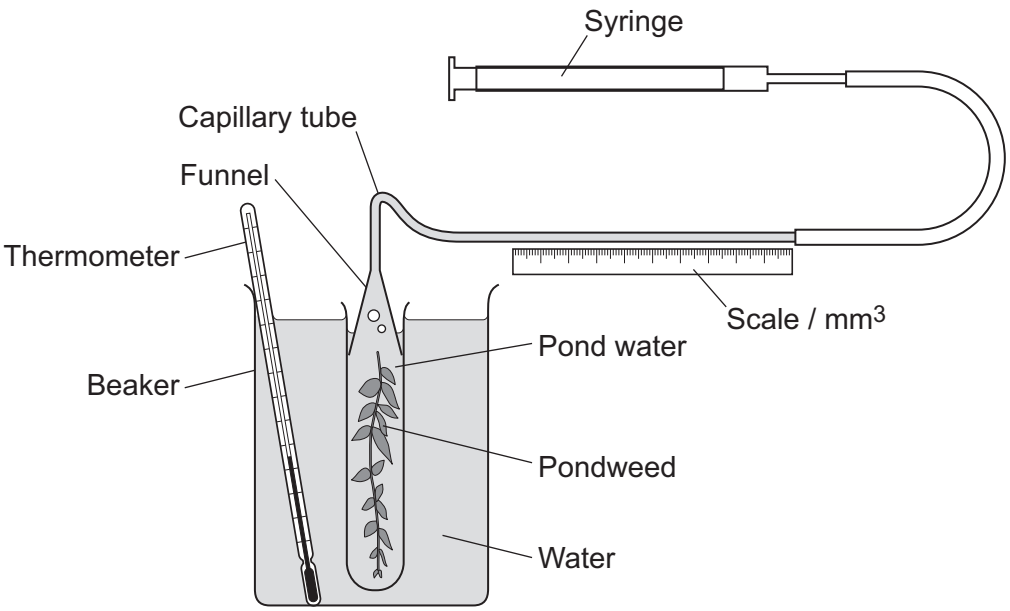

Figure 1

Figure 1 shows the equipment used by a student to investigate the rate of photosynthesis.

The equipment was set up in sunlight.

www.xtrapapers.com

Do not write outside the box

The student used the following standard procedure.

1 Collect the gas given off by the plant in the funnel for 30 minutes.
2 Use the syringe to pull the gas into the capillary tubing.
3 Record the volume of gas using the scale.
4 Repeat steps 1–3 after 2, 4, 6, 8, 10 and 12 hours.

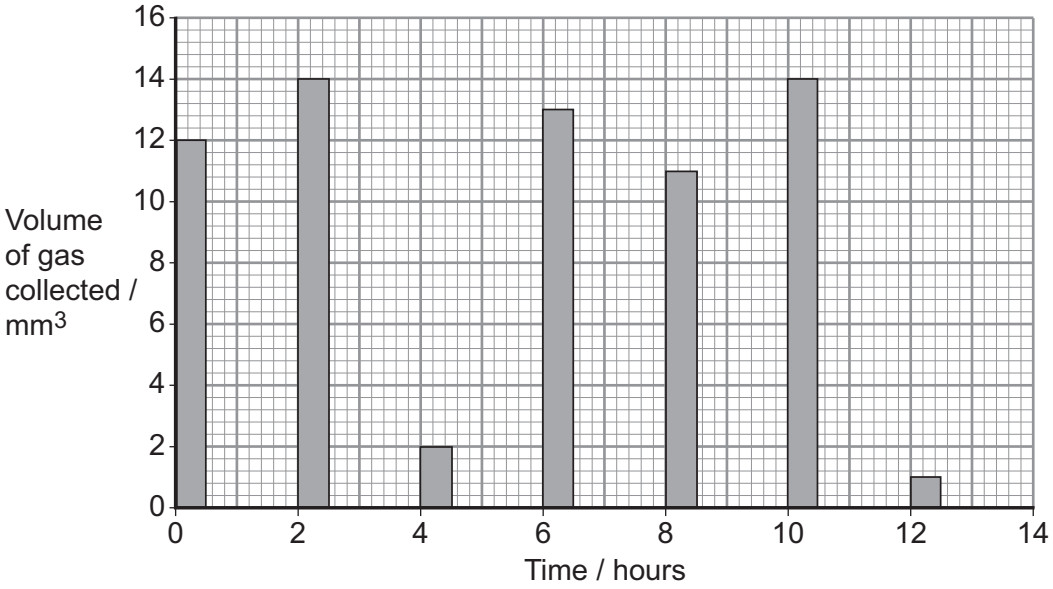

Figure 2

The student's results are shown in **Figure 2**.

Use information from **Figure 1** and **Figure 2** to answer the following questions.

0 1 . 2 Which stage of photosynthesis produced the results shown in **Figure 2**?

Give an explanation for your answer.

[3 marks]

Stage _____

Explanation _____

_____

_____

_____

_____

0 1 . 3 Suggest a possible reason for the results at 4.0–4.5 hours and 12.0–12.5 hours in **Figure 2**.

[1 mark]

_____

_____

6

Turn over ▶

www.xtrapapers.com

Do not write outside the box

0 2

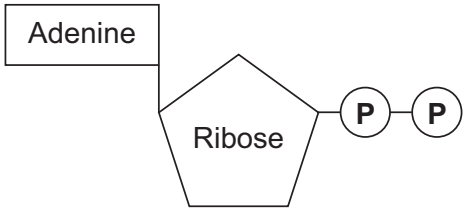

Figure 3

ATP is used to release energy for cell activity.

Figure 3 shows a molecule of adenosine diphosphate (ADP).

0 2 . 1 Complete **Figure 3** to show a molecule of ATP.

[1 mark]

0 2 . 2 ATP is produced during the different stages of respiration.

Complete **Table 1** to show which site each stage of respiration occurs in.

Tick (✓) **three** boxes.

[3 marks]

Table 1

	Site of each stage				
Stage of respiration	**cell membrane**	**cell cytoplasm**	**golgi apparatus**	**mitochondrion**	**ribosome**
Glycolysis					
Krebs cycle					
Electron Transfer Chain					

www.xtrapapers.com

Do not write outside the box

0 2 . 3 Describe how ATP is used and produced during glycolysis.

[3 marks]

0 2 . 4 There are two types of respiration: aerobic and anaerobic.

Give **one** advantage of aerobic respiration compared with anaerobic respiration.

[1 mark]

8

Turn over for the next question

www.xtrapapers.com

Do not write outside the box

0 3 A woman visits a very hot country. Her body helps to control her core body temperature by sweating.

0 3 . 1 What is the normal body temperature range?

[1 mark]

From _____ °C to _____ °C

0 3 . 2 The woman starts to feel ill because her blood pressure is too low. The low blood pressure was caused by sodium chloride deficiency.

Give **two** symptoms the woman would experience due to low blood pressure.

[2 marks]

1 _____

_____

2 _____

_____

0 3 . 3 Describe how the adrenal cortex responds to the low blood pressure.

[3 marks]

_____

_____

_____

_____

_____

_____

_____

_____

6

END OF QUESTIONS

www.xtrapapers.com

Do not write outside the box

There are no questions printed on this page

DO NOT WRITE ON THIS PAGE
ANSWER IN THE SPACES PROVIDED

www.xtrapapers.com

Do not write outside the box

There are no questions printed on this page

DO NOT WRITE ON THIS PAGE
ANSWER IN THE SPACES PROVIDED

Copyright information

For confidentiality purposes, from the November 2015 examination series, acknowledgements of third party copyright material will be published in a separate booklet rather than including them on the examination paper or support materials. This booklet is published after each examination series and is available for free download from www.aqa.org.uk after the live examination series.

Permission to reproduce all copyright material has been applied for. In some cases, efforts to contact copyright-holders may have been unsuccessful and AQA will be happy to rectify any omissions of acknowledgements. If you have any queries please contact the Copyright Team, AQA, Stag Hill House, Guildford, GU2 7XJ.

Copyright © 2018 AQA and its licensors. All rights reserved.