www.xtrapapers.com
www.PapaCambridge.com

UNIVERSITY OF CAMBRIDGE INTERNATIONAL EXAMINATIONS
International General Certificate of Secondary Education

GEOGRAPHY **0460/22**

Paper 2 **October/November 2010**

INSERT

1 hour 30 minutes

READ THESE INSTRUCTIONS FIRST

This Insert contains Photographs A and B for Question 3 and Fig. 6 for Question 4.

This document consists of **4** printed pages.

© UCLES 2010

www.xtrapapers.com
www.PapaCambridge.com

Photograph A for Question 3

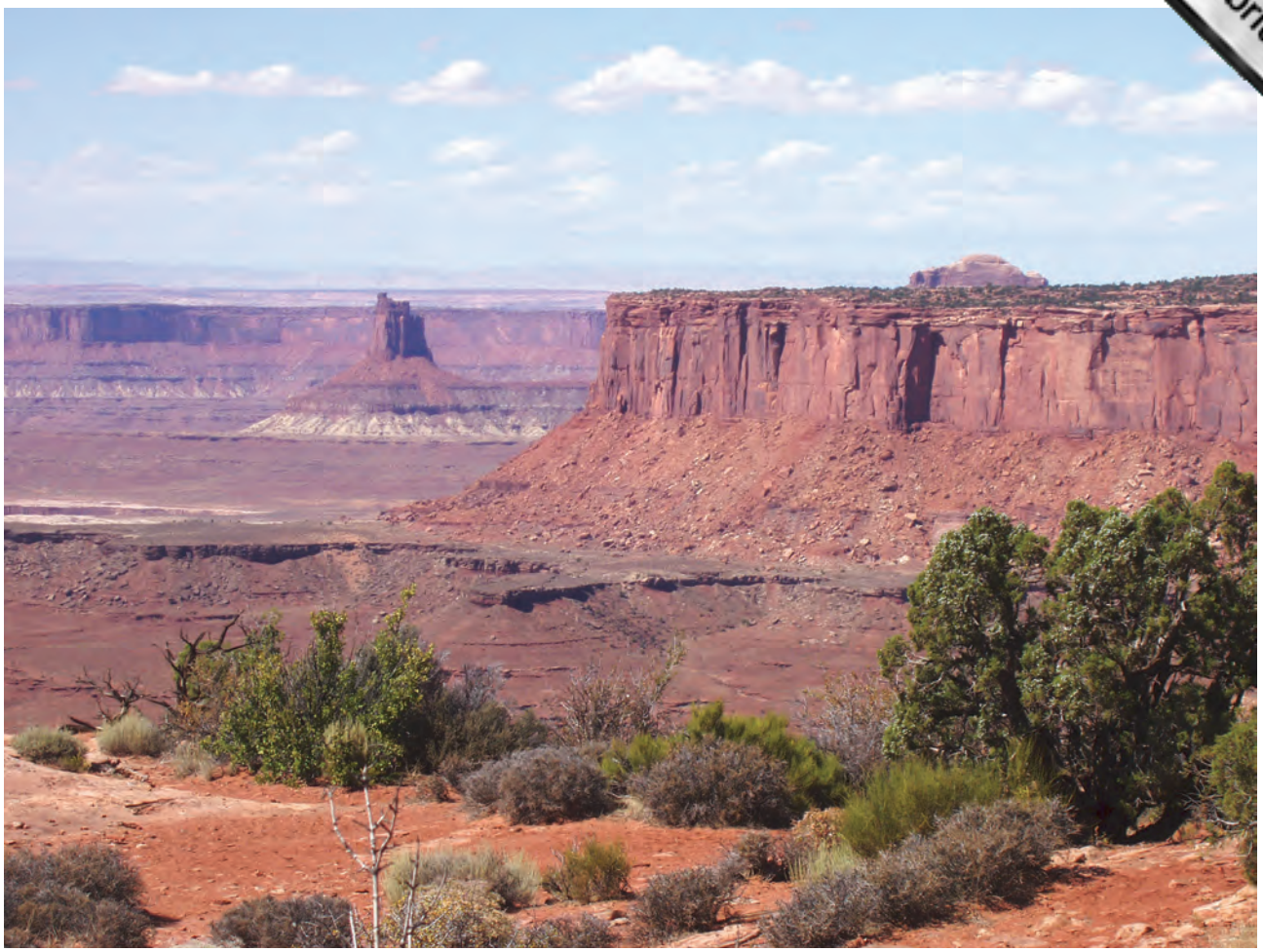

www.xtrapapers.com
www.PapaCambridge.com

Photograph B for Question 3

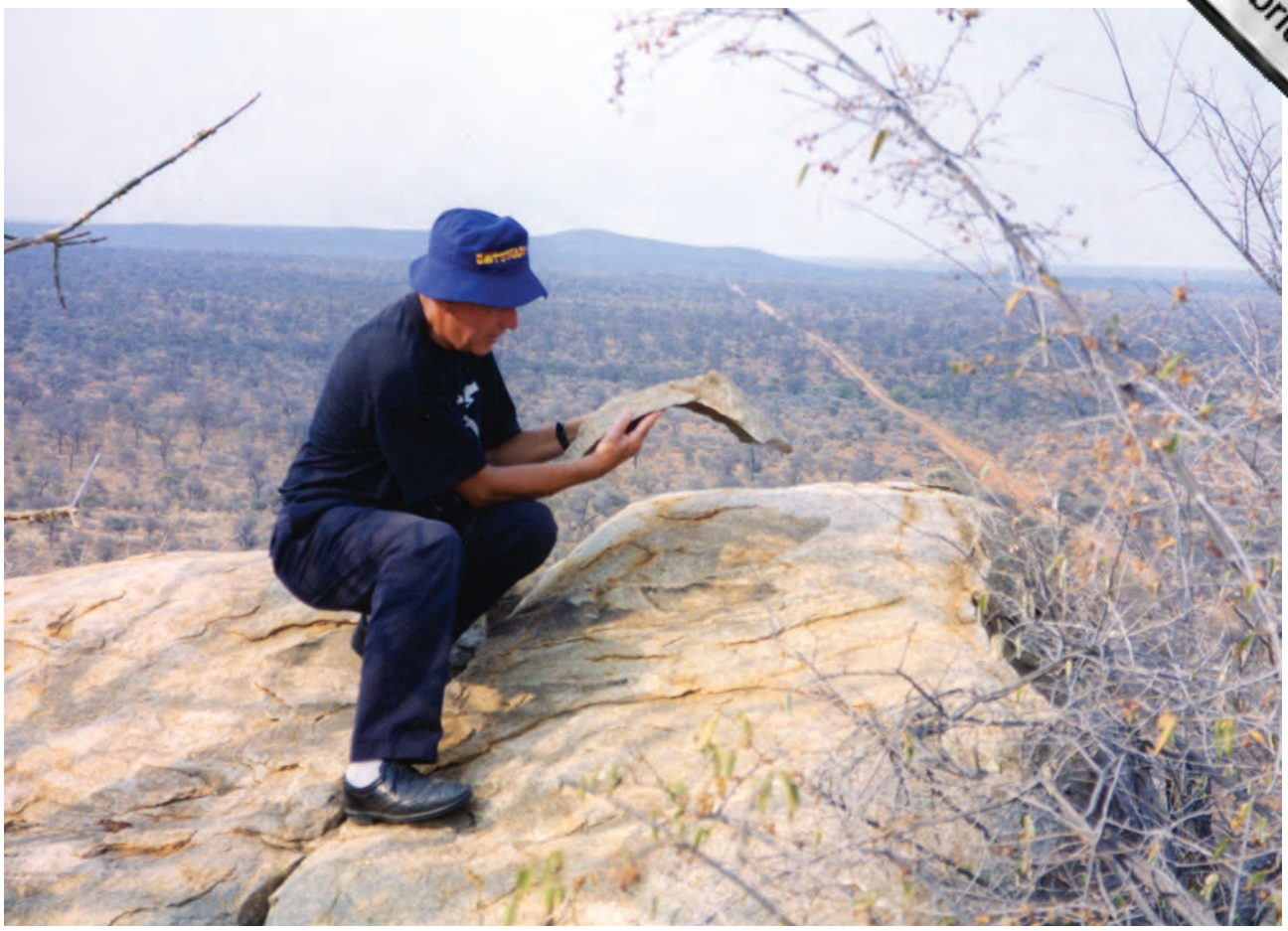

www.xtrapapers.com
www.PapaCambridge.com

Fig. 6 for Question 4

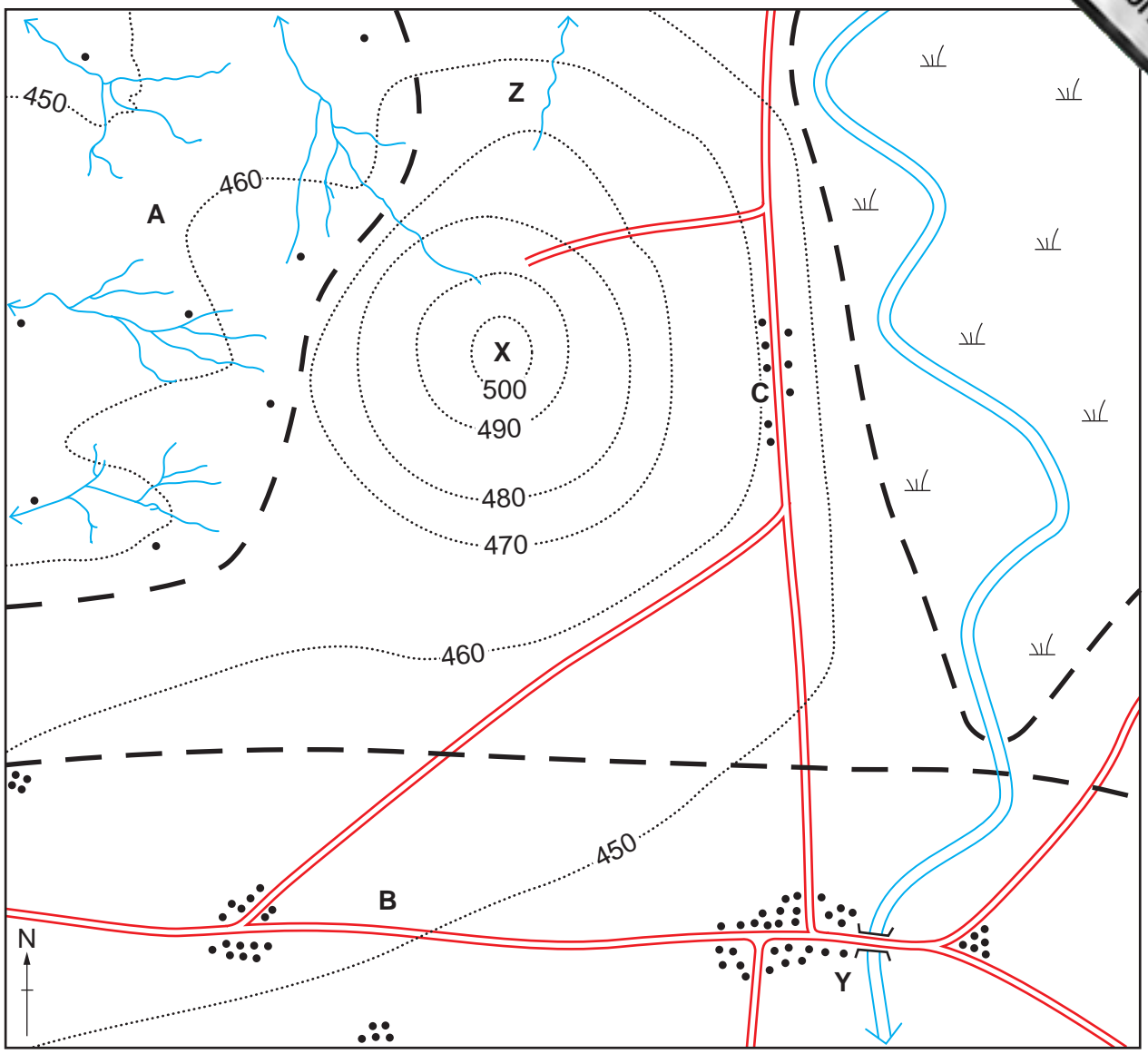

0 1
km

Key

- river
- stream
- marsh
- road with bridge
- building
- boundaries of areas **A**, **B** and marsh
- 470 contour with height in metres

University of Cambridge International Examinations is part of the Cambridge Assessment Group. Cambridge Assessment is the brand name of University of