www.xtrapapers.com
www.PapaCambridge.com

UNIVERSITY OF CAMBRIDGE INTERNATIONAL EXAMINATIONS
International General Certificate of Secondary Education

CANDIDATE NAME	

CENTRE NUMBER						CANDIDATE NUMBER				

5545678956

PHYSICS **0625/02**

Paper 2 Core **October/November 2008**

1 hour 15 minutes

Candidates answer on the Question Paper.

No Additional Materials are required.

READ THESE INSTRUCTIONS FIRST

Write your Centre number, candidate number and name on all the work you hand in.
Write in dark blue or black pen.
You may use a soft pencil for any diagrams, graphs or rough working.
Do not use staples, paper clips, highlighters, glue or correction fluid.
DO **NOT** WRITE IN ANY BARCODES.

Answer **all** questions.
You may lose marks if you do not show your working or if you do not use appropriate units.
Take the weight of 1 kg to be 10 N (i.e. acceleration of free fall = 10 m/s^2).

At the end of the examination, fasten all your work securely together.
The number of marks is given in brackets [ ] at the end of each question or part question.

For Examiner's Use	
1	
2	
3	
4	
5	
6	
7	
8	
9	
10	
11	
12	
Total	

This document consists of **16** printed pages.

© UCLES 2008

www.xtrapapers.com
www.PapaCambridge.com

1

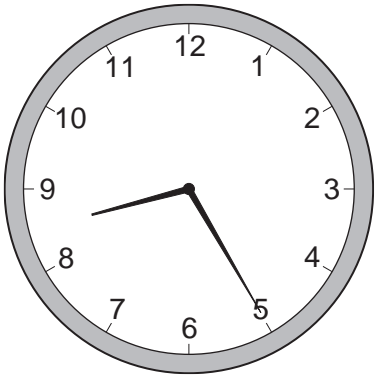

Fig. 1.1

A boy is fishing in a river. Nearby, a ferry-boat is taking passengers backwards and fo across the river.

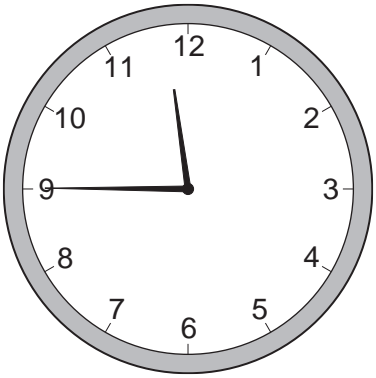

Fig. 1.2

When he starts fishing one morning, the boy's wristwatch is as shown in Fig. 1.1.
When he finishes his morning's fishing, the wristwatch is as shown in Fig. 1.2.

(a) For how many minutes was the boy fishing?

number of minutes = ... [3]

(b) It takes the ferry-boat 20 minutes to load up passengers, take them across the river, load up with passengers at the other side, and return, to start all over again.
Calculate how many journeys, across the river and back, the ferry made whilst the boy was fishing.

number of journeys = ... [2]

[Total: 5]

www.xtrapapers.com
www.PapaCambridge.com

2

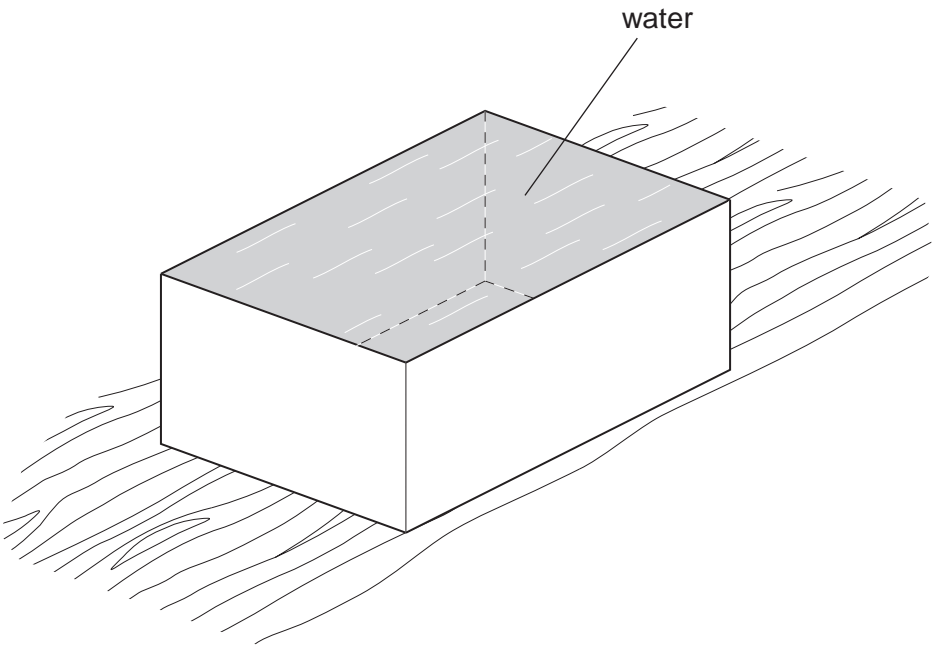

Fig. 2.1

The tank in Fig. 2.1 measures 2.0 m × 1.5 m × 1.0 m. It is full of water.

(a) Calculate the volume of the tank.

volume = ... [3]

(b) Water has a density of 1000 kg/m^3.
Calculate the mass of water in the tank.

mass = ... [3]

[Total: 6]

www.xtrapapers.com
www.PapaCambridge.com

3 A spring is hung from a beam, and a load is suspended from it.
Fig. 3.1 shows the spring before and after suspending the load.

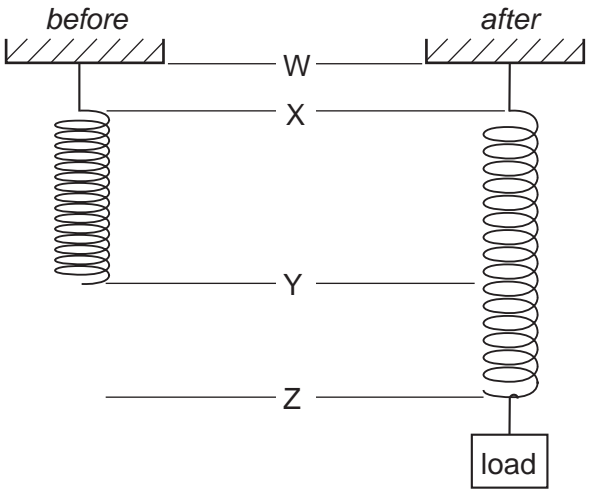

Fig. 3.1

(a) Using the letters on Fig. 3.1, state which distance you would need to measure in order to find the extension of the spring.

distance = ... [1]

(b)

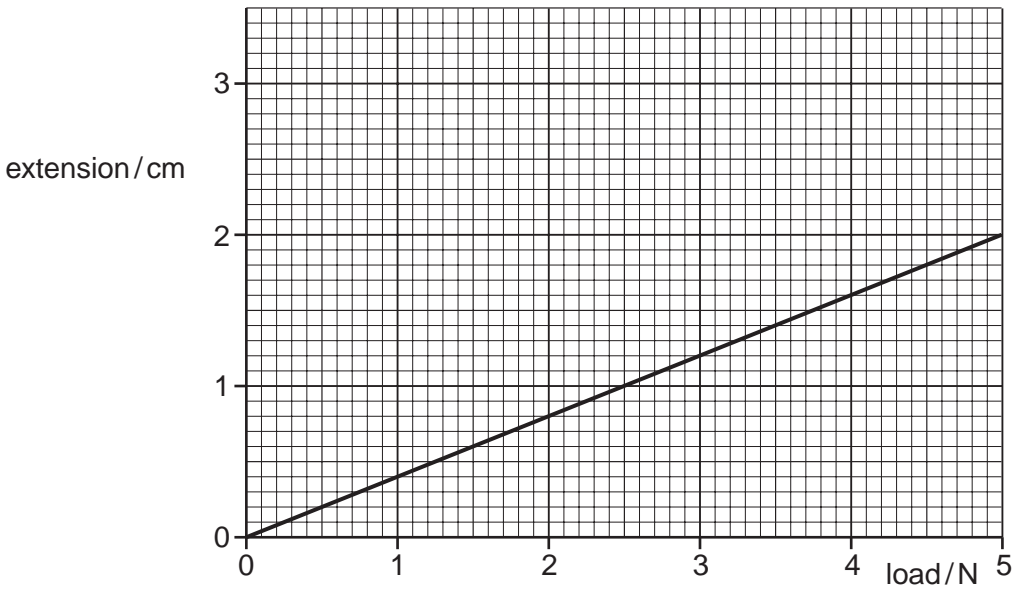

Fig. 3.2

An experimenter measures the extension of the spring with different loads, and obtains the graph shown in Fig. 3.2.

(i) When the experimenter hangs an unknown load on the spring, the extension of the spring is 1.7 cm.
Use Fig. 3.2 to find the weight of the unknown load.

weight = ... N [1]

www.xtrapapers.com

www.PapaCambridge.com

(ii) State the value of the tension in the spring when this load is hanging from it.

tension = ... [2]

(iii) The load is pulled down further.
State what happens to the tension in the spring.

..... [1]

(iv) After being pulled down, the load is released.
State what happens to the load immediately after it is released.

.....

..... [1]

[Total: 6]

www.xtrapapers.com
www.PapaCambridge.com

4

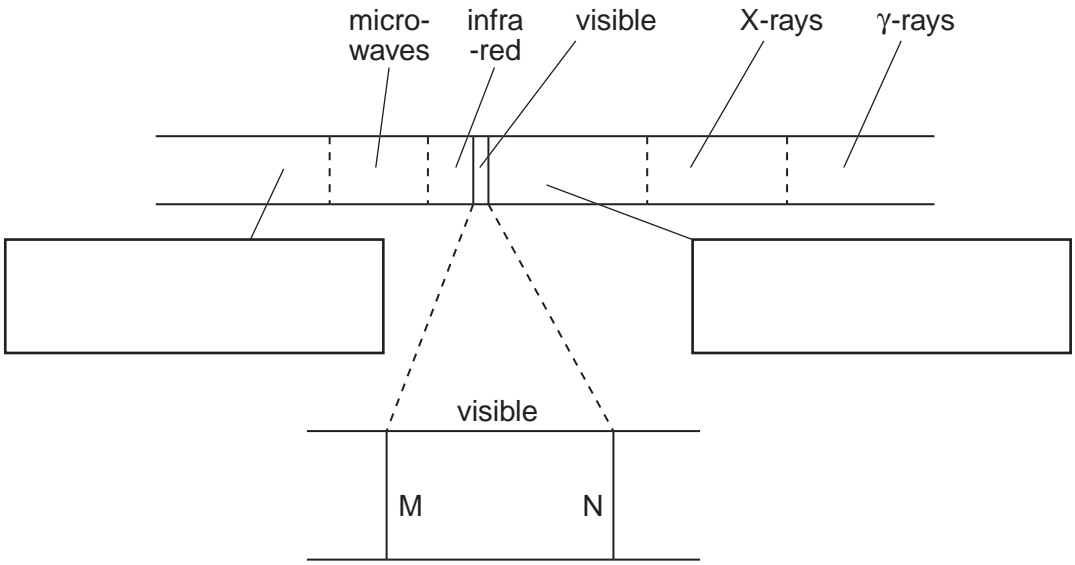

Fig. 4.1

Fig. 4.1 represents the regions of the electromagnetic spectrum, with an enlargement of the visible light part of the spectrum.

(a) Two of the regions have not been named in Fig. 4.1.
In the two boxes below the spectrum, write the names of these regions. [2]

(b) Write "long wavelength" next to the long wavelength end of the electromagnetic spectrum. [1]

(c) State one use for the radiation of each of the following regions.

microwaves .....

infra-red .....

γ-rays .....
[3]

(d) State the colour you would expect to find

(i) at end M of the visible spectrum, ...

(ii) at end N of the visible spectrum. .....
[2]

[Total: 8]

www.xtrapapers.com
www.PapaCambridge.com

5 **(a)** Make the following sentences about sound echoes correct by crossing out the in alternatives. An example has been given to help you.

(example) An echo is caused when a sound wave hits a large ~~small~~ ~~thin~~ obstacle.

(i) An echo is a sound wave which is reflected / refracted / dispersed by an obstacle. [1]

(ii) An echo from a stationary obstacle has
a greater frequency than
the same frequency as
a smaller frequency than
the sound hitting the obstacle. [1]

(b)

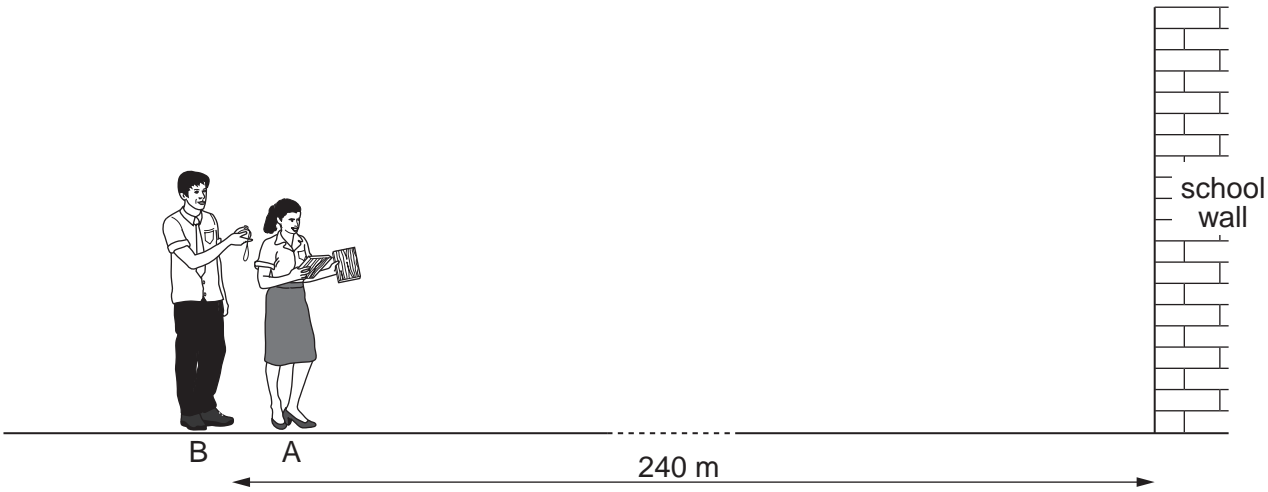

Fig. 5.1

Two students, A and B, are trying to use echoes to enable them to measure the speed of sound. Student A has two blocks of wood that make a loud sound when banged together. Student B has a stopwatch. They stand 240 m from the school wall, as shown in Fig. 5.1.

Student A bangs the blocks together and, at the same time, B starts the stopwatch. B stops the stopwatch when he hears the echo. The watch then reads 1.6 s.

(i) How far did the sound travel during the 1.6 s? ..... m [1]

(ii) Calculate the speed of sound.

speed of sound = ... m/s [3]

www.xtrapapers.com
www.PapaCambridge.com

(iii) The students expected that the value for the speed of sound would be ci[illegible] 330 m/s.

Suggest two reasons that might explain why the students' value was different from what was expected.

1. .....

2. ..... [2]

[Total: 8]

6

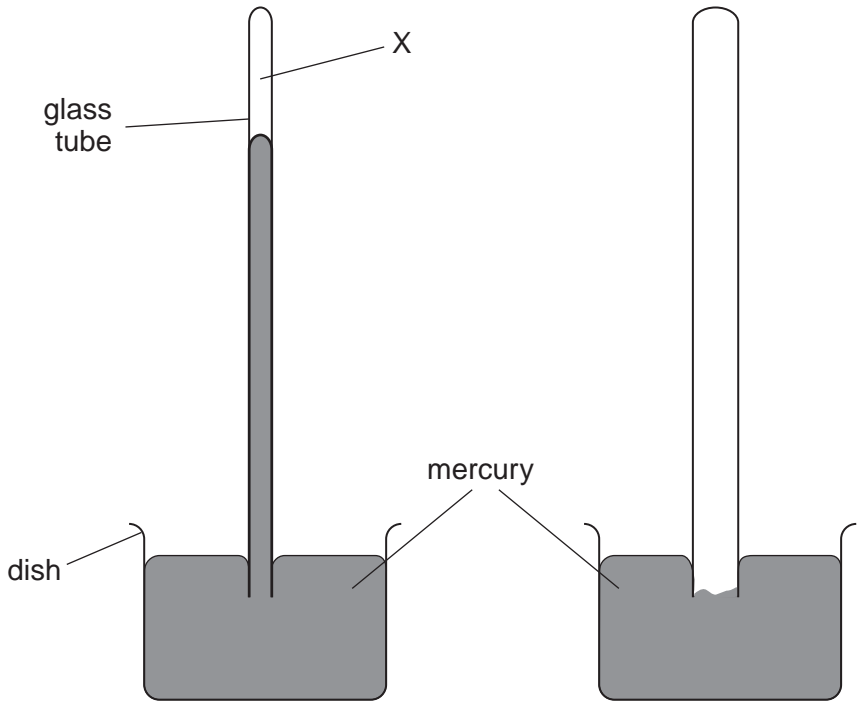

Fig. 6.1

Fig. 6.1 shows two mercury barometers standing side by side. The right-hand diagram is incomplete. The space labelled X is a vacuum.

(a) On the left-hand barometer, carefully mark the distance that would have to be measured in order to find the value of the atmospheric pressure. [2]

(b) A small quantity of air is introduced into X.

(i) State what happens to the mercury level in the tube.

..... [1]

(ii) In terms of the behaviour of the air molecules, explain your answer to **(b)(i)**.

.....

..... [2]

(c) The space above the mercury in the right-hand barometer is a vacuum.

www.xtrapapers.com
www.PapaCambridge.com

(d) The left-hand tube now has air above the mercury; the right-hand tube has a vac
Complete the table below, using words chosen from the following list, to indicate
effect of changing the external conditions.

rises **falls** **stays the same**

change	effect on the level of the mercury in the left-hand tube	effect on the level of the mercury in the right-hand tube
atmospheric pressure rises		
temperature rises		

[4]

[Total: 10]

7

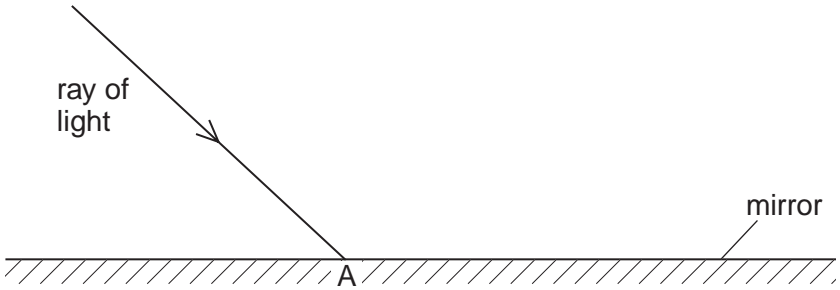

Fig. 7.1

This question requires the use of a ruler or other straight edge. Fig. 7.1 shows a ray of light striking a plane mirror.

(a) On Fig. 7.1,

(i) draw the normal to the mirror at A, [1]

(ii) draw the path of the reflected ray, [1]

(iii) mark and label the angle of incidence, i, [1]

(iv) mark and label the angle of reflection, r. [1]

(b) State the equation that links i and r.

..... [1]

(c) On Fig. 7.1

(i) draw another mirror which is perpendicular to the one in the diagram and 2 cm to the right of A, [1]

(ii) draw the path of the ray of light after reflection from this second mirror. [1]

www.xtrapapers.com
www.PapaCambridge.com

8

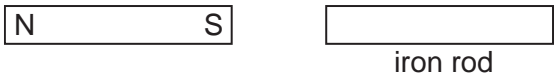

Fig. 8.1

(a) An iron rod is placed next to a bar magnet, as shown in Fig. 8.1.

(i) On Fig. 8.1, mark clearly the north pole and the south pole that are induced in the iron rod. [1]

(ii) What happens to the magnet and the rod? Tick one box.

nothing ☐
they attract ☐
they repel ☐ [1]

(b)

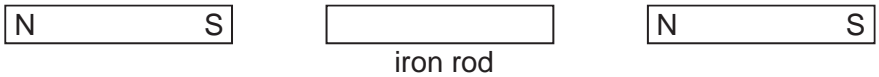

Fig. 8.2

A second bar magnet is now placed next to the iron rod, as shown in Fig. 8.2.

(i) On Fig. 8.2, mark clearly the magnetic poles induced in the iron rod. [1]

(ii) What happens to the iron rod and the second magnet? Tick one box.

nothing ☐
they attract ☐
they repel ☐ [1]

(c)

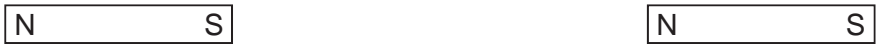

Fig. 8.3

The iron rod is removed, leaving the two magnets, as shown in Fig. 8.3.

What happens to the two magnets? Tick one box.

nothing ☐
they attract ☐
they repel ☐ [1]

www.xtrapapers.com

www.PapaCambridge.com

(d) The second magnet is removed and replaced by a charged plastic rod, as sh
Fig. 8.4.

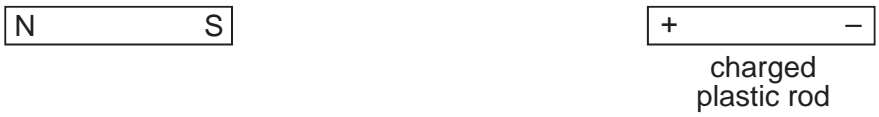

Fig. 8.4

What happens to the magnet and the plastic rod? Tick one box.

nothing ☐

they attract ☐

they repel ☐ [1]

[Total: 6]

www.xtrapapers.com
www.PapaCambridge.com

9

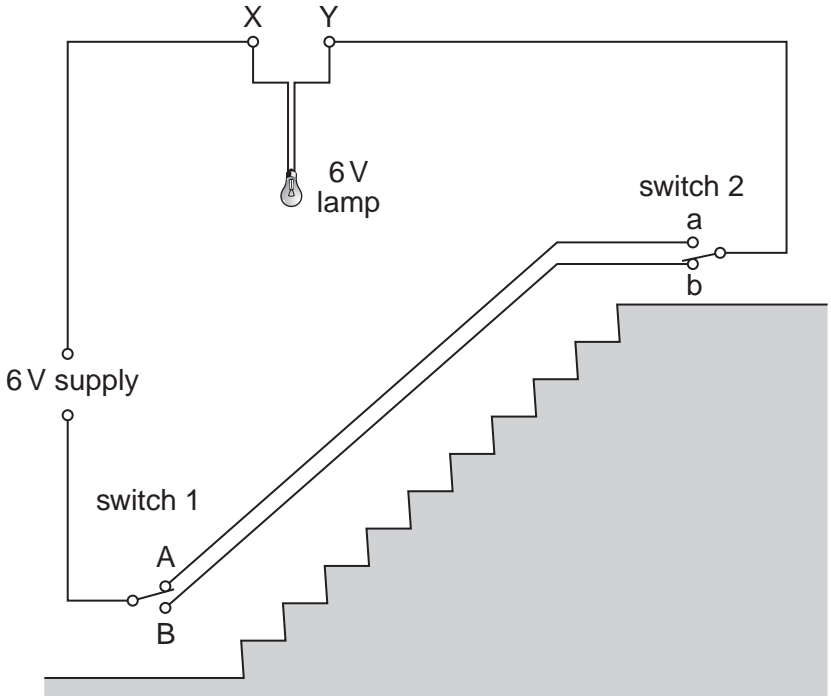

Fig. 9.1

A toymaker wires a circuit in a toy house, so that a 6 V lamp can be switched on using switch 1 at the bottom of the stairs or switch 2 at the top of the stairs.
The circuit is shown in Fig. 9.1.

(a) When switch 1 is in position A, what is the position of switch 2 so that the lamp is lit?

..... [1]

(b) When switch 2 is in position b, what is the position of switch 1 so that the lamp is lit?

..... [1]

(c) The lamp has a resistance of 4.0 Ω.

Calculate the current in the circuit.

current = ... [4]

www.xtrapapers.com

www.PapaCambridge.com

(d) The toymaker decides he wants to have two 6 V lamps in the circuit with the 6 V s

Which of the following means of connecting the lamps between X and Y, shown
Fig. 9.2, is the best? Give two reasons for your answer.

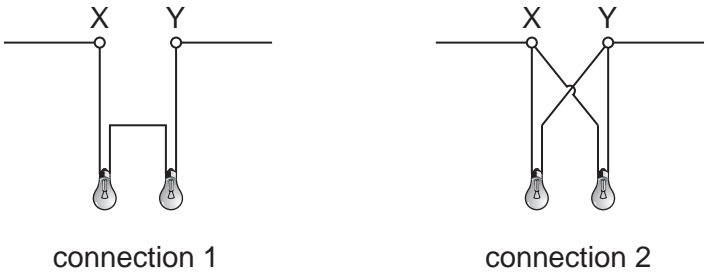

Fig. 9.2

Which is best? .....

Reason 1 .....

Reason 2 ..... [3]

[Total: 9]

www.xtrapapers.com
www.PapaCambridge.com

10

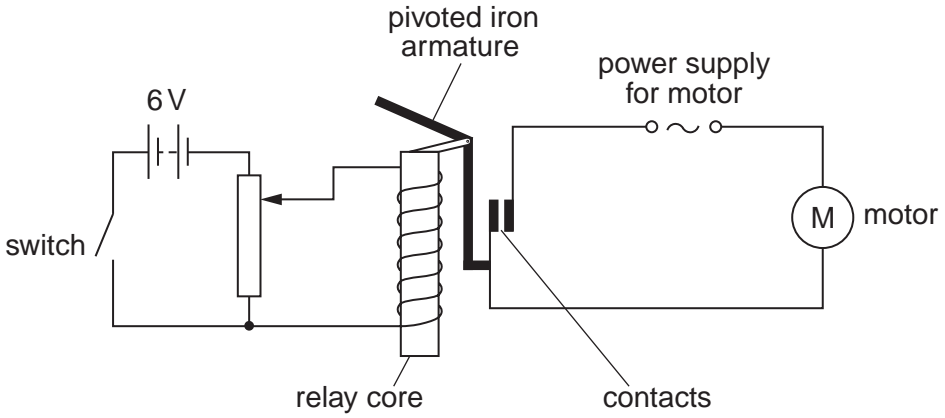

Fig. 10.1

The circuit in Fig. 10.1 shows an electromagnetic relay being used to switch an electric on and off. The relay coil has a much greater resistance than the potential divider.

(a) The relay operates when there is a potential difference of 3 V across the coil.
On Fig. 10.1, mark the position of the slider of the potential divider when the relay just operates. [1]

(b) Describe how the relay closes the contacts in the motor circuit.

.....

.....

.....

.....

..... [3]

[Total: 4]

www.xtrapapers.com
www.PapaCambridge.com

11

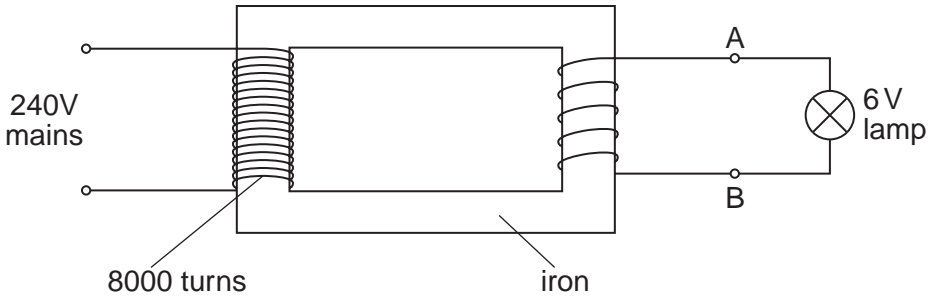

Fig. 11.1

Fig. 11.1 shows a transformer being used to operate a 6 V lamp from a 240 V mains s

(a) What name is given to the piece of iron that links the two coils?

..... [1]

(b) For the transformer to operate, must the mains supply be a.c., d.c., or doesn't it matter?

..... [1]

(c) Using the information on Fig. 11.1, calculate the number of turns on the secondary coil.

number of turns = ... [3]

(d) State why it would not be wise to connect a 1.5 V lamp between A and B.

..... [1]

[Total: 6]

www.xtrapapers.com

www.PapaCambridge.com

12 The nucleus of one of the different nuclides of polonium can be represented by the symbol

$$^{218}_{84}\text{Po}$$

(a) State the proton number of this nuclide. ..... [1]

(b) State the nucleon number of this nuclide. ..... [1]

(c) The nucleus decays according to the following equation.

$$^{218}_{84}\text{Po} \rightarrow {}^{214}_{82}\text{Pb} + \text{emitted particle}$$

(i) State the proton number of the emitted particle. ..... [1]

(ii) State the nucleon number of the emitted particle. ..... [1]

(iii) Name the emitted particle. Tick one box.

α-particle	☐
β-particle	☐
neutron	☐
proton	☐

[1]

[Total: 5]

Permission to reproduce items where third-party owned material protected by copyright is included has been sought and cleared where possible. Every reasonable effort has been made by the publisher (UCLES) to trace copyright holders, but if any items requiring clearance have unwittingly been included, the publisher will be pleased to make amends at the earliest possible opportunity.

University of Cambridge International Examinations is part of the Cambridge Assessment Group. Cambridge Assessment is the brand name of University of Cambridge Local Examinations Syndicate (UCLES), which is itself a department of the University of Cambridge.