www.xtrapapers.com

OCR
Oxford Cambridge and RSA

A Level Mathematics B (MEI)

H640/03 Pure Mathematics and Comprehension

Printed Answer Booklet

Friday 15 June 2018 – Afternoon

Time allowed: 2 hours

You must have:
- Question Paper H640/03 (inserted)
- Insert (inserted)

You may use:
- a scientific or graphical calculator

First name	
Last name	

Centre number						Candidate number				

INSTRUCTIONS
- The Question Paper and Insert will be found inside the Printed Answer Booklet.
- Use black ink. HB pencil may be used for graphs and diagrams only.
- Complete the boxes provided on the Printed Answer Booklet with your name, centre number and candidate number.
- Answer **all** the questions.
- **Write your answer to each question in the space provided in the Printed Answer Booklet.** If additional space is required, you should use the lined page(s) at the end of this booklet. The question number(s) must be clearly shown.
- Do **not** write in the barcodes.
- You are permitted to use a scientific or graphical calculator in this paper.
- Final answers should be given to a degree of accuracy appropriate to the context.

INFORMATION
- You are advised that an answer may receive **no marks** unless you show sufficient detail of the working to indicate that a correct method is used. You should communicate your method with correct reasoning.
- The Printed Answer Booklet consists of **20** pages. The Question Paper consists of **8** pages.

© OCR 2018 [603/1002/9]
DC (NH/SW) 173035/4 **R**
OCR is an exempt Charity

www.xtrapapers.com

Section A (60 marks)

1	
2	
3	

© OCR 2018

www.xtrapapers.com

4(i)	
4(ii)	

© OCR 2018

www.xtrapapers.com

4(iii)	
4(iv)	
5(i)	

© OCR 2018

www.xtrapapers.com

5(ii)

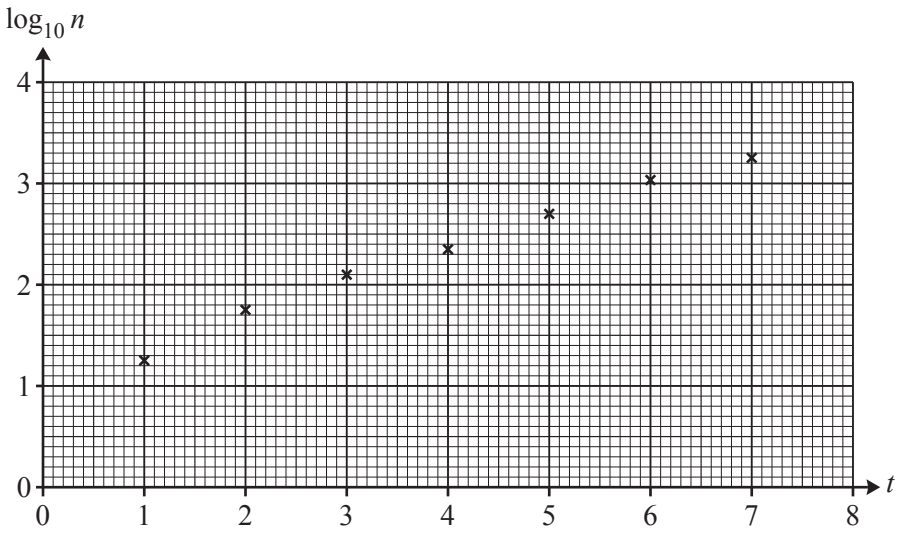

Fig. 5

5(iii)

www.xtrapapers.com

5(iv)	
6	

© OCR 2018

www.xtrapapers.com

7

© OCR 2018

www.xtrapapers.com

8(i)	
8(ii)	

(answer space continued on next page)

© OCR 2018

www.xtrapapers.com

8(ii)	(continued)
9(i)	
9(ii)	

© OCR 2018

www.xtrapapers.com

10(i)	

© OCR 2018

www.xtrapapers.com

10(ii)	

© OCR 2018

www.xtrapapers.com

Section B (15 marks)

The questions in this section refer to the article on the Insert. You should read the article before attempting the questions.

11 Line 8 states that $\frac{a+b}{2} \geqslant \sqrt{ab}$ for a, $b \geqslant 0$. Explain why the result cannot be extended to apply in each of the following cases.

(i) One of the numbers a and b is positive and the other is negative. **[1]**

(ii) Both numbers a and b are negative. **[1]**

11(i)	
11(ii)	

© OCR 2018

www.xtrapapers.com

12 Lines 5 and 6 outline the stages in a proof that $\frac{a+b}{2} \geqslant \sqrt{ab}$. Starting from $(a-b)^2 \geqslant 0$, give a detailed proof of the inequality of arithmetic and geometric means. **[3]**

12

© OCR 2018

www.xtrapapers.com

13 Consider a geometric sequence in which all the terms are positive real numbers. Show that, for any three consecutive terms of this sequence, the middle one is the geometric mean of the other two. **[3]**

13

© OCR 2018

www.xtrapapers.com

PLEASE DO NOT WRITE ON THIS PAGE

© OCR 2018

www.xtrapapers.com

14

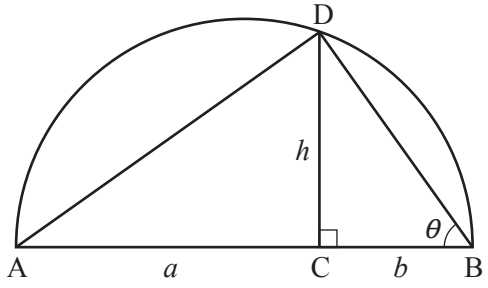

Fig. C1.3

(i) In Fig. C1.3, angle CBD = θ. Show that angle CDA is also θ, as given in line 23. **[2]**

(ii) Prove that $h = \sqrt{ab}$, as given in line 24. **[2]**

14(i)

© OCR 2018

www.xtrapapers.com

14(ii)	

© OCR 2018

www.xtrapapers.com

15 It is given in lines 31–32 that the square has the smallest perimeter of all rectangles with the same area. Using this fact, prove by contradiction that among rectangles of a given perimeter, $4L$, the square with side L has the largest area. **[3]**

15

© OCR 2018

www.xtrapapers.com

ADDITIONAL ANSWER SPACE

If additional space is required, you should use the following lined page(s). The question number(s) must be clearly shown in the margin(s).

© OCR 2018

www.xtrapapers.com

OCR
Oxford Cambridge and RSA

Copyright Information

OCR is committed to seeking permission to reproduce all third-party content that it uses in its assessment materials. OCR has attempted to identify and contact all copyright holders whose work is used in this paper. To avoid the issue of disclosure of answer-related information to candidates, all copyright acknowledgements are reproduced in the OCR Copyright Acknowledgements Booklet. This is produced for each series of examinations and is freely available to download from our public website (www.ocr.org.uk) after the live examination series.

If OCR has unwittingly failed to correctly acknowledge or clear any third-party content in this assessment material, OCR will be happy to correct its mistake at the earliest possible opportunity.

For queries or further information please contact the Copyright Team, First Floor, 9 Hills Road, Cambridge CB2 1GE.

OCR is part of the Cambridge Assessment Group; Cambridge Assessment is the brand name of University of Cambridge Local Examinations Syndicate (UCLES), which is itself a department of the University of Cambridge.

© OCR 2018