www.xtrapapers.com

OCR
Oxford Cambridge and RSA

F

GCSE (9–1) Mathematics

J560/02 Paper 2 (Foundation Tier)

Monday 6 November 2017 – Morning

Time allowed: 1 hour 30 minutes

You may use:
- Geometrical instruments
- Tracing paper

Do not use:
- A calculator

First name	
Last name	

Centre number						Candidate number				

INSTRUCTIONS
- Use black ink. You may use an HB pencil for graphs and diagrams.
- Complete the boxes above with your name, centre number and candidate number.
- Answer **all** the questions.
- Read each question carefully before you start to write your answer.
- Where appropriate, your answers should be supported with working. Marks may be given for a correct method even if the answer is incorrect.
- Write your answer to each question in the space provided.
- If additional space is required, you should use the lined page(s) at the end of this booklet. The question number(s) must be clearly shown.
- Do **not** write in the barcodes.

INFORMATION
- The total mark for this paper is **100**.
- The marks for each question are shown in brackets **[ ]**.
- This document consists of **20** pages.

© OCR 2017 [601/4606/0]
DC (LK/CGW) 148702/5
OCR is an exempt Charity

www.xtrapapers.com

Answer **all** the questions.

1 A fair spinner has six sides.
They are labelled 1, 1, 2, 4, 4, 5.

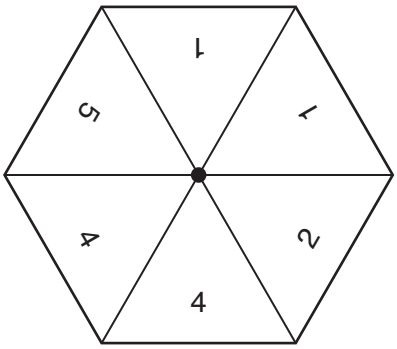

The diagram shows a probability scale.

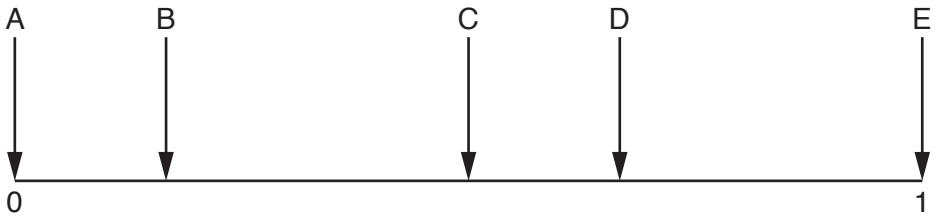

Which arrow shows the probability of

(a) scoring a 2,

(a) .....**[1]**

(b) scoring a number less than 6,

(b) .....**[1]**

(c) scoring a 1 or a 4?

(c) .....**[1]**

© OCR 2017

www.xtrapapers.com

2

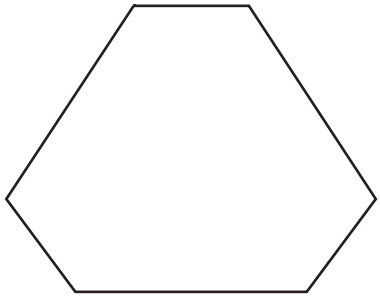

(a) Write down the number of lines of symmetry of this hexagon.

(a) ..... **[1]**

(b)

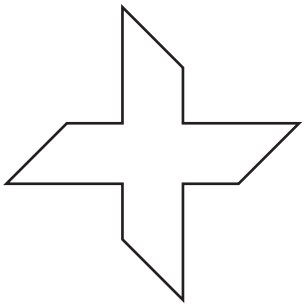

Write down the order of rotation symmetry of this shape.

(b) ..... **[1]**

(c) A triangle has just one line of symmetry.

Write down the mathematical name of this type of triangle.

(c) ..... **[1]**

(d) Sara says

All parallelograms have 2 lines of symmetry and rotation symmetry of order 2.

Explain why Sara is not correct.

.....

..... **[1]**

© OCR 2017

www.xtrapapers.com

3 A 100 g packet of tea costs £4.16.
A 25 g packet of the same tea costs £1.05.

Which packet is better value for money?
Show how you decide.

..... **[3]**

4 One morning, **eight** buses arrive at a bus stop.
The number of minutes late for each bus is shown below.

0 7 2 6 9 2 0 7

In the afternoon, two more buses arrive at the bus stop.

The median number of minutes late of **all ten** buses is 3.5.
The mode number of minutes late of **all ten** buses is 0.

How many minutes late were the two afternoon buses?

..... and ..... minutes **[3]**

© OCR 2017

www.xtrapapers.com

5 Write 0.26 as a fraction.
Give your answer in its simplest form.

..... **[2]**

6 **(a)** Simplify fully.

(i) $4(c + 2d) + 3(3c - 5d)$

(a)(i) ..... **[3]**

(ii) $4a \times 5b$

(ii) ..... **[1]**

(b) Factorise fully.

(i) $6g + 8h$

(b)(i) ..... **[1]**

(ii) $5x^2 - 15x$

(ii) ..... **[2]**

© OCR 2017

www.xtrapapers.com

7 **(a)** Work out.

(i) $1 + 4 \div 2$

(a)(i) ..... **[1]**

(ii) $2 + 5 \times (8 - 4)$

(ii) ..... **[1]**

(b) Evaluate.

(i) 2^5

(b)(i) ..... **[1]**

(ii) $\sqrt{400}$

(ii) ..... **[1]**

(c) Estimate the value of

$$\frac{23.1 \times 3.9}{8.12}.$$

(c) ..... **[3]**

© OCR 2017

www.xtrapapers.com

8

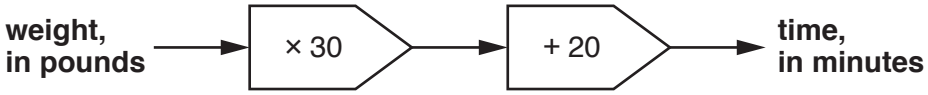

This is a rule to find the time, in minutes, needed to roast lamb.

(a) Use the rule to work out the time needed to roast a piece of lamb which weighs 4 pounds.

(a) ..... minutes **[2]**

(b) A different piece of lamb takes 95 minutes to roast.

Use the rule to work out the weight of this piece of lamb.

(b) ..... pounds **[2]**

© OCR 2017

www.xtrapapers.com

9

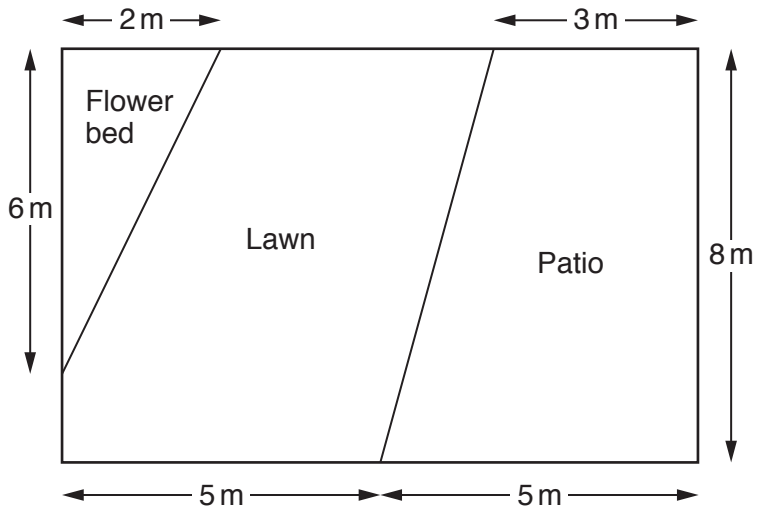

The diagram represents a rectangular garden of length 10 m and width 8 m.
The flower bed is a triangle and the patio is a trapezium.
The rest of the garden is lawn.

Not to scale

Work out the area of the lawn.

..... m^2 **[6]**

© OCR 2017

www.xtrapapers.com

10

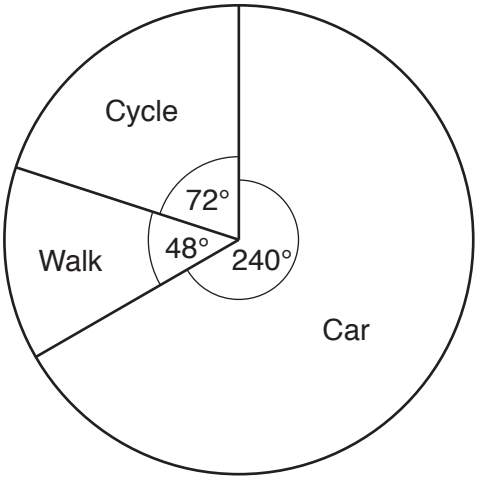

This pie chart shows how the employees of a business travel to work.

Not to scale

(a) Find the ratio of the number of employees who cycle to work to the number of employees who walk to work.
Give your answer in its simplest form.

(a) ..... **:** ..... **[2]**

(b) 80 employees travel to work by car.

Work out the number of employees who cycle to work and the number of employees who walk to work.

(b) cycle .....

walk ..... **[3]**

© OCR 2017

www.xtrapapers.com

11 **(a)** Georgia is 4 feet 2 inches tall.
There are 12 inches in a foot.

Use the conversion, 1 inch = 2.5 centimetres, to convert Georgia's height into metres.

(a) ..... m **[3]**

(b) Owen weighs 6 stones 4 pounds.
There are 14 pounds in a stone.

Use the conversion, 2.2 pounds = 1 kilogram, to convert Owen's weight into kilograms.

(b) ..... kg **[3]**

© OCR 2017

www.xtrapapers.com

12 Jack carries out a survey in his school.
He selects 50 students, at random, and asks them

Do you think that it is a good idea to have women-only railway carriages?

These are his results.

	Number of students
Yes	32
No	13
Don't know	5

(a) What percentage of the students in Jack's survey answered 'Yes'?

(a) ..... % **[3]**

(b) Jack says

My survey shows that people in England think that it is a good idea to have women-only railway carriages.

Explain why Jack may be wrong.

.....

..... **[1]**

© OCR 2017

www.xtrapapers.com

13

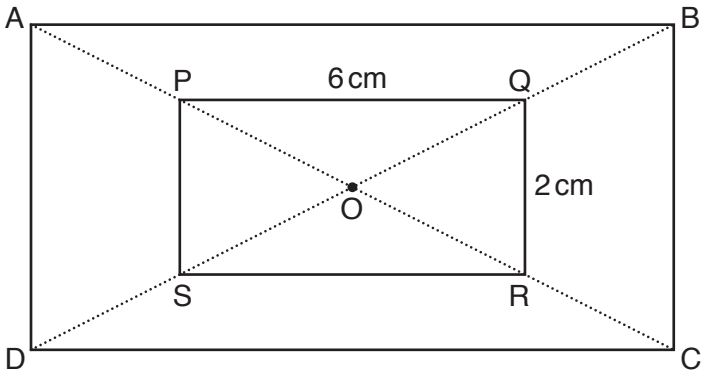

ABCD and PQRS are rectangles.
O is the centre of both rectangles.

Not to scale

AC is a straight line passing through P, O and R.
BD is a straight line passing through Q, O and S.

PQ = 6 cm and QR = 2 cm.
The perimeter of rectangle ABCD is 40 cm.

Work out the length and width of rectangle ABCD.

length = ... cm

width = ... cm **[3]**

© OCR 2017

www.xtrapapers.com

14

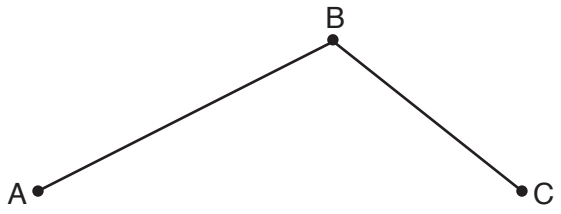

Halina cycled from A to B at an average speed of 26 km per hour.
She then cycled from B to C at an average speed of 20 km per hour.

Not to scale

She left A at 10.00 am, did not stop at B and arrived at C at 3.00 pm.

(a) It took Halina x hours to cycle from A to B.

(i) Explain why the distance from A to B, in kilometres, is $26x$.

.....

..... **[1]**

(ii) Write down an expression, in terms of x, for the **time** taken to cycle from B to C.

(a)(ii) ..... hours **[2]**

(iii) Hence show that the **distance** from B to C, in kilometres, is $100 - 20x$.

..... **[1]**

(b) The **total distance** cycled by Halina from A to C is 118 km.

Find the distance from A to B.

(b) ..... km **[4]**

© OCR 2017

www.xtrapapers.com

15

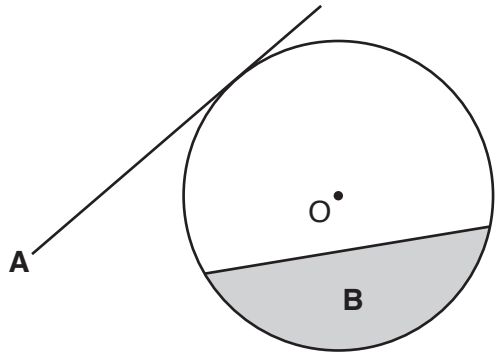

The diagram shows a circle, centre O.

Write down the mathematical name of

(a) line **A**,

(a) ..... **[1]**

(b) shaded region **B**.

(b) ..... **[1]**

16 **(a)** Write the next term in each of these sequences.

(i) 1 1 2 3 5 8

(a)(i) ..... **[1]**

(ii) 2 4 8 16 32 64

(ii) ..... **[1]**

(b) Write an expression for the *n*th term of the sequence below.

15 12 9 6

(b) ..... **[2]**

© OCR 2017

www.xtrapapers.com

17 Andrew is thinking of a number.

- It is between 1 and 150.
- It is one more than a square number.
- It is three less than a cube number.
- It is not a prime number.

What is Andrew's number?
You must show all your reasoning.

..... **[4]**

18 **(a)** Factorise.

$x^2 - 43^2$

(a) ..... **[1]**

(b) Calculate.

$57^2 - 43^2$

(b) ..... **[2]**

© OCR 2017

www.xtrapapers.com

19 The angles in a triangle are in the ratio 1 : 2 : 3.

(a) Show that the triangle is a right-angled triangle. **[2]**

(b) The hypotenuse of the triangle is 15 cm long.

Calculate the length of the shortest side in the triangle.

(b) ..... cm **[4]**

20 There is a total of 250 men, women and children on a train.
The ratio of men to women is 4 : 5.
The ratio of women to children is 10 : 7.

How many men are on the train?

..... **[4]**

© OCR 2017

www.xtrapapers.com

21

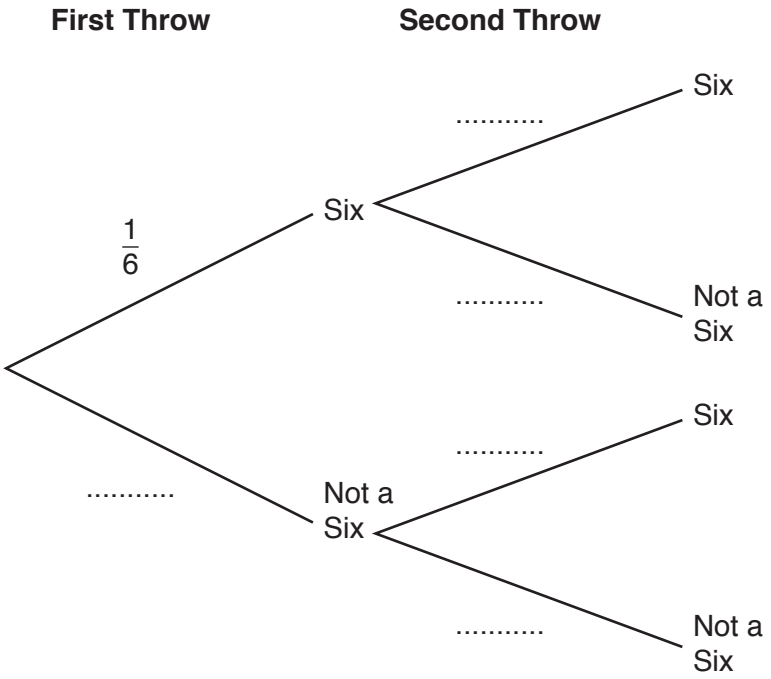

(a) Noah starts to draw a tree diagram showing the outcomes of throwing a six when a fair dice is thrown twice.

(i) Complete the tree diagram. **[1]**

(ii) What is the probability of throwing two sixes?

(a)(ii) ..... **[2]**

(b) Cara throws the same dice three times.

Show that the probability that Cara does not throw a six until her third throw is $\frac{25}{216}$. **[2]**

© OCR 2017

www.xtrapapers.com

22 **(a)** Beth is given the following question.

> Work out
>
> $$4.1 \times 10^5 \times 3 \times 10^2.$$
>
> Give your answer in standard form.

This is Beth's answer to the question.

$$12.3 \times 10^7$$

Explain why Beth's answer is incorrect.

.....

..... **[1]**

(b) Show that

$$4.5 \times 10^2 + 7.3 \times 10^3 = 7.75 \times 10^3.$$

[2]

© OCR 2017

www.xtrapapers.com

23 **(a)** n is an integer.

(i) Explain why $2n + 1$ is an odd number.

.....

..... **[1]**

(ii) Write down an algebraic expression for the next odd number after $2n + 1$.

(a)(ii) ..... **[1]**

(b) Use algebra to show that the sum of two consecutive odd numbers will always be a multiple of 4. **[2]**

END OF QUESTION PAPER

© OCR 2017

www.xtrapapers.com

ADDITIONAL ANSWER SPACE

If additional space is required, you should use the following lined page(s). The question number(s) must be clearly shown in the margin(s).

OCR
Oxford Cambridge and RSA

Copyright Information

OCR is committed to seeking permission to reproduce all third-party content that it uses in its assessment materials. OCR has attempted to identify and contact all copyright holders whose work is used in this paper. To avoid the issue of disclosure of answer-related information to candidates, all copyright acknowledgements are reproduced in the OCR Copyright Acknowledgements Booklet. This is produced for each series of examinations and is freely available to download from our public website (www.ocr.org.uk) after the live examination series.

If OCR has unwittingly failed to correctly acknowledge or clear any third-party content in this assessment material, OCR will be happy to correct its mistake at the earliest possible opportunity.

For queries or further information please contact the Copyright Team, First Floor, 9 Hills Road, Cambridge CB2 1GE.

OCR is part of the Cambridge Assessment Group; Cambridge Assessment is the brand name of University of Cambridge Local Examinations Syndicate (UCLES), which is itself a department of the University of Cambridge.

© OCR 2017