www.xtrapapers.com

Surname	Centre Number	Candidate Number
Other Names		0

GCSE

4242/01

S17-4242-01-R1

GEOGRAPHY

(Specification B)
FOUNDATION TIER
UNIT 2
SECTION A

TUESDAY, 6 JUNE 2017 – AFTERNOON

30 minutes

For Examiner's use only		
Question	**Maximum Mark**	**Mark Awarded**
1.	**30**	

4242 010001

This paper is to be collected in after 30 minutes.

INSTRUCTIONS TO CANDIDATES

Use black ink or black ball-point pen.

Write your name, centre number and candidate number in the spaces at the top of this page.

Answer **all** parts of this question in parts *(a)* to *(d)*. There is a choice in part *(e)*.

Write your answers in the spaces provided in this booklet.

If additional space is required you should use the continuation lines at the end of this booklet. The question number(s) should be clearly shown.

INFORMATION FOR CANDIDATES

The number of marks is given in brackets [ ] at the end of each question or part-question.

You are reminded that assessment will take into account the quality of written communication used in the case study question.

© WJEC CBAC Ltd.

www.xtrapapers.com

Examiner only

Theme 3: UNEVEN DEVELOPMENT AND SUSTAINABLE ENVIRONMENTS

Answer **all** *parts of (a) to (d) in this question. There is a choice of question in (e).*

1.

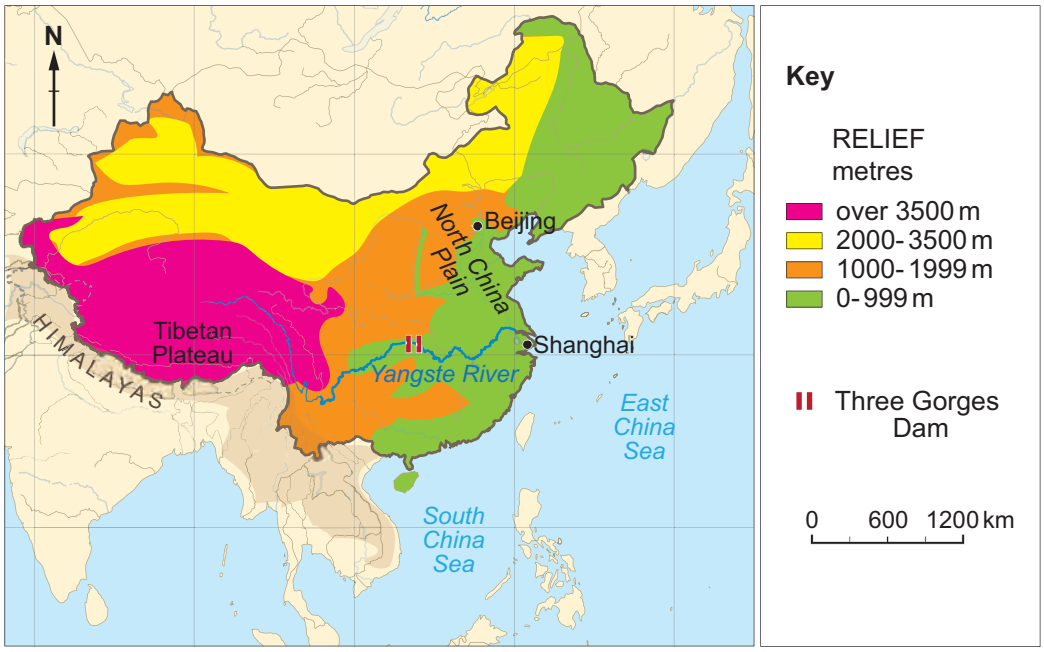

(a) Study the map below. It shows the location of the Three Gorges Dam on the Yangste River in China.

Complete the passage using the words and figures from the box below. [4]

east	west	north	East China Sea	South China Sea	Himalayas
		3,500	400	1,300	2,000

The source of the Yangste River is located in the Tibetan Plateau where the land is over ..... metres above sea level. The direction of flow of the river is ..... as it flows towards the ..... . The Three Gorges Dam is located approximately ..... kilometres from the mouth of the Yangste River.

www.xtrapapers.com

Examiner only

(b)

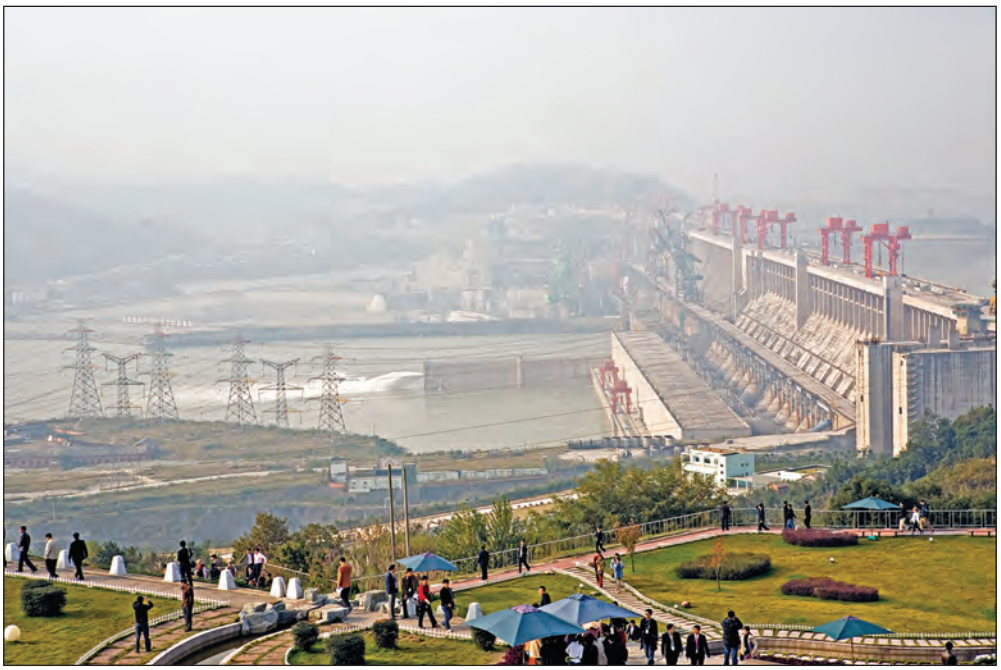

(i) The photograph below shows the Three Gorges Dam on the Yangste River. It is an example of a multipurpose scheme.

Match each statement in the box below with the correct ending. The statements describe some of the advantages of the Three Gorges Dam. One statement has been done for you. [3]

The dam is a tourist attraction …	which helps improve income from trade.
Water is provided for agriculture …	which creates many tertiary jobs in the area.
Electricity is generated …	which helps improve profit for farmers.
Large ships can now travel 2,000 km inland …	which reduces greenhouse gas emissions from coal-fired power stations.

(ii) Give **two** problems caused by building large multipurpose schemes. [2]

.....

.....

.....

.....

4242 010003

www.xtrapapers.com

Examiner only

(c)

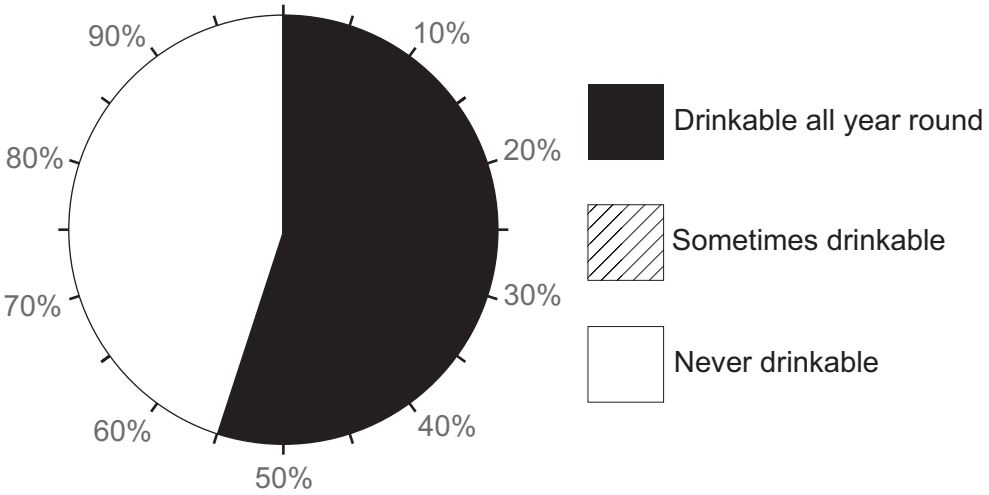

(i) In China, pollution is an increasing problem. The table below shows information on river water quality in China.

Water Quality	Percent (%)
Drinkable all year round	55
Sometimes drinkable	40
Never drinkable	5

Use the information in the table to complete the pie chart below. [2]

www.xtrapapers.com

Examiner only

(ii)

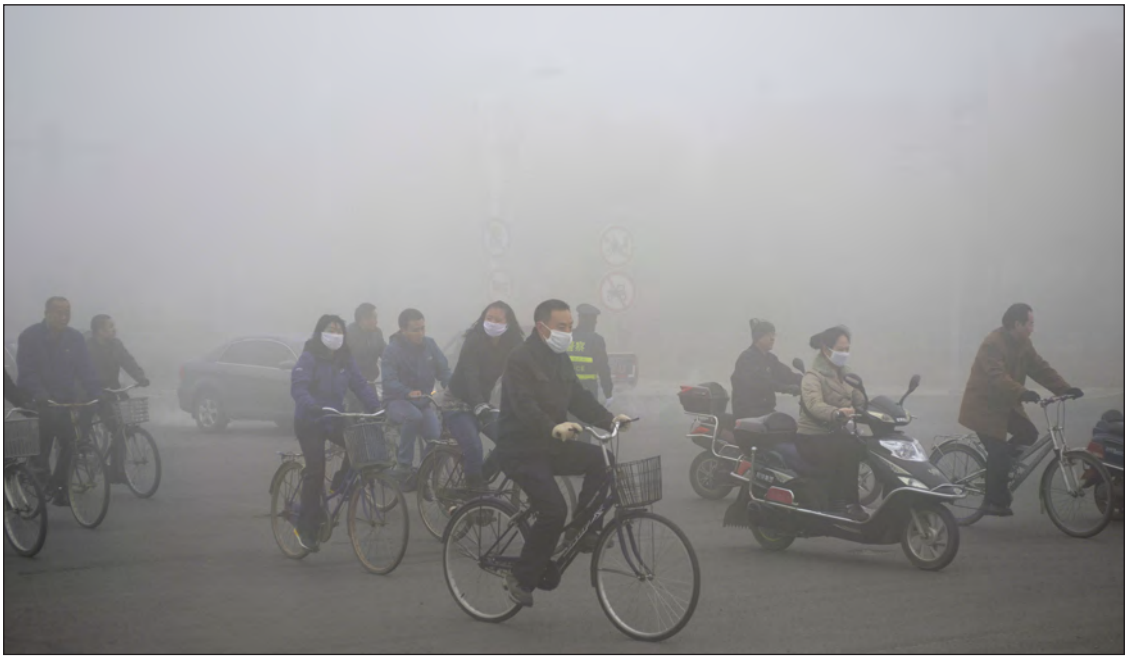

China's largest cities also experience air pollution. The photograph below shows air pollution in Beijing, the capital city of China.

Suggest **two** ways that air pollution could have an impact on people living in Beijing. Use the photograph to help your answer. [4]

.....

.....

.....

.....

.....

.....

4242 010005

www.xtrapapers.com

Examiner only

(iii)

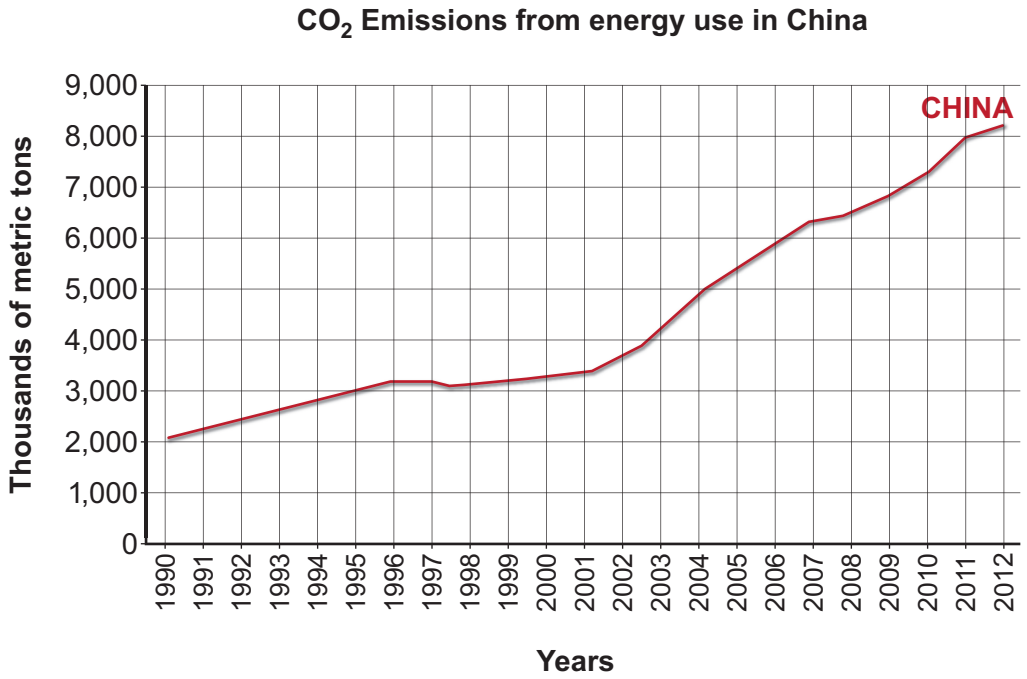

Study the graph below.

Describe the trend in carbon dioxide (CO_2) emissions in China. Use figures from the graph to support your answer. [2]

.....

.....

.....

(d) (i) Carbon dioxide (CO_2) is a major cause of global climate change. Describe **two** impacts of climate change on the environment. [4]

.....

.....

.....

.....

.....

.....

www.xtrapapers.com

Examiner only

(ii)

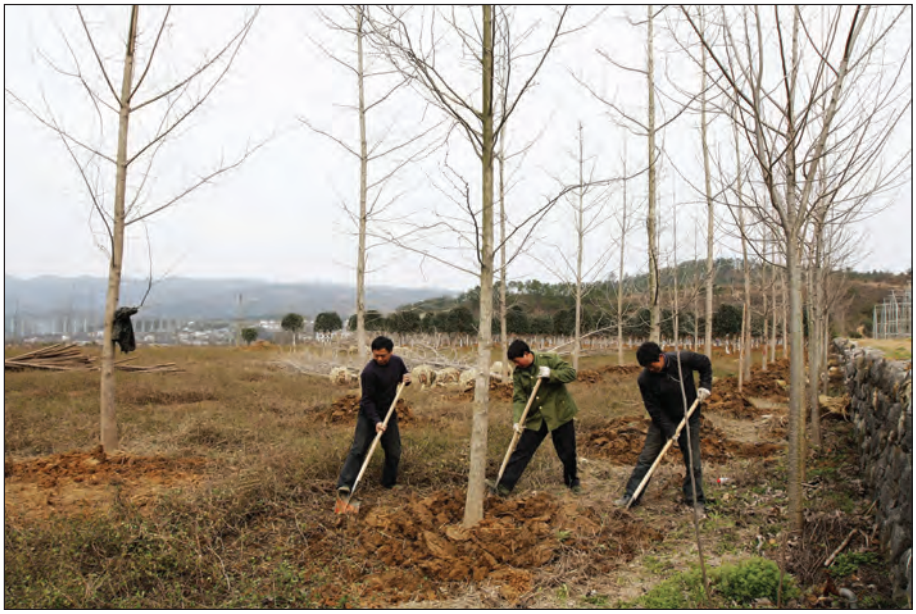

Study the photograph below. It shows tree planting in an area of China. This is one strategy that can be used to restore damaged environments.

Suggest benefits that this strategy could have for China. [4]

.....

.....

.....

.....

.....

.....

www.xtrapapers.com

Examiner only

(e) **Case studies**

Answer only **one** *of the questions,* **either** *(i)* **or** *(ii).*

Either,

Tick (✓) your choice

(i) A case study about aid:

- Name the aid project;
- Explain why the aid was needed;
- Describe the effectiveness of the aid project.

☐

Or,

(ii) A case study about a multinational company (MNC) which has located some of its activities in a **more developed country**:

- Name the MNC and the country;
- Explain why the MNC located in this country;
- Describe the effects of the MNC locating in this country.

☐

[5]

.....

.....

.....

.....

.....

.....

.....

.....

.....

.....

.....

.....

.....

.....

.....

www.xtrapapers.com

Examiner only

End of Theme 3

30

END OF PAPER

www.xtrapapers.com

Examiner only

For continuation only.

www.xtrapapers.com

BLANK PAGE