www.xtrapapers.com

Surname	Centre Number	Candidate Number
Other Names		0

wjec cbac

GCSE

4231/02

S17-4231-02

GEOGRAPHY

(Specification A)
HIGHER TIER
UNIT 1: Core Geography

MONDAY, 22 MAY 2017 – AFTERNOON

1 hour 45 minutes

For Examiner's use only		
Question	**Maximum Mark**	**Mark Awarded**
1.	**15**	
2.	**15**	
3.	**15**	
4.	**15**	
5.	**15**	
6.	**15**	
Total	**90**	

4231 020001

INSTRUCTIONS TO CANDIDATES

Use black ink or black ball-point pen.

Write your name, centre number and candidate number in the spaces at the top of this page.

Answer **all** questions.

Write your answers in the spaces provided in this booklet. Where the space is not sufficient for your answer, continue the answer at the back of the booklet, taking care to number the continuation correctly.

INFORMATION FOR CANDIDATES

The number of marks is given in brackets at the end of each question or part-question.

You are reminded that assessment will take into account the quality of written communication used in your answers that involve extended writing.

© WJEC CBAC Ltd.

www.xtrapapers.com

Examiner only

Answer **all** *questions.*

Theme 1 – Water

1.

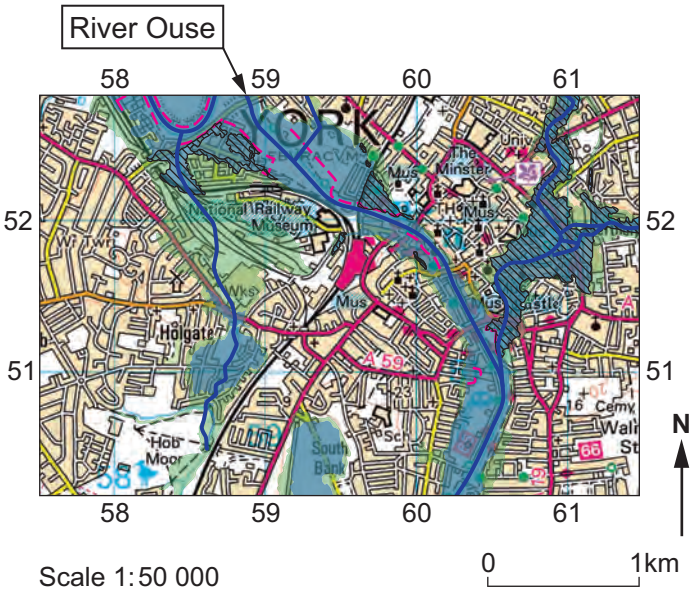

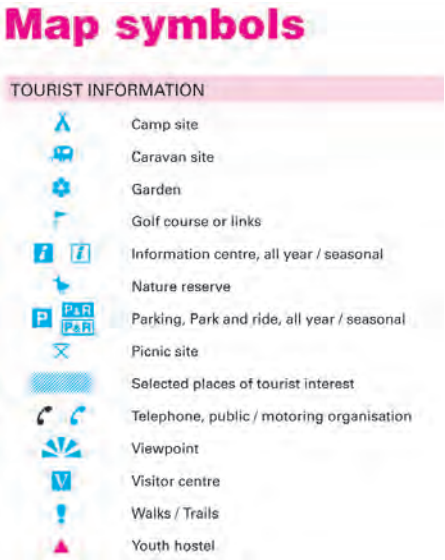

(a) Study the OS map below.

York city centre

Key

- Main river channels
- Areas with flood defences built
- High risk of flooding
- Medium risk of flooding

(i) Underline the correct answer to complete the following sentences. [2]

Approximately ***15%*** / ***35%*** / ***55%*** of York city centre is at high or medium risk of flooding.

One grid square that has some areas with flood defences is ***5851*** / ***5160*** / ***6051***.

(ii) Explain **two** reasons why areas of York have a high risk of being flooded. Use evidence from the map to help you. [4]

1. .....

.....

.....

2. .....

.....

.....

www.xtrapapers.com

Examiner only

(b) Name and describe **one** hard engineering strategy used to manage river flooding. [3]

Strategy: .....

.....

.....

.....

.....

.....

(c) Describe how rivers can have positive effects on the lives of people. [6]
Use one or more examples to help your answer.

.....

.....

.....

.....

.....

.....

.....

.....

.....

.....

.....

.....

.....

.....

.....

.....

.....

4231 020003

www.xtrapapers.com

Examiner only

Theme 2 – Climate Change

2.

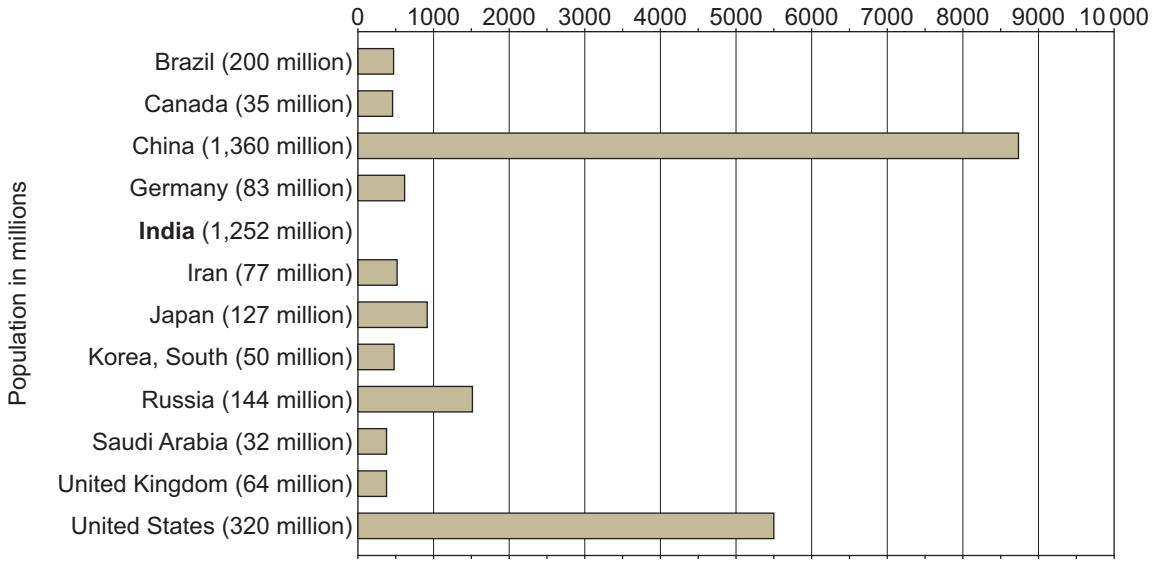

(a) Study the graph below.

Carbon dioxide emissions (million metric tonnes)

(i) Give the total carbon dioxide emissions of China. [1]

..... million metric tonnes

(ii) Complete the graph using the following information: [1]

Country	carbon dioxide emissions (million metric tonnes)
India	1700

(iii) Suggest reasons to explain the difference between the total emissions of the United States and India. [3]

.....

.....

.....

.....

www.xtrapapers.com

Examiner only

(b) Describe the actions of individual people that contribute to the greenhouse effect. [4]

(c) "People's actions are causing climate change."
To what extent does **evidence** support this statement? [6]

4231 020005

www.xtrapapers.com

Examiner only

Theme 3 – Living in an Active Zone

3.

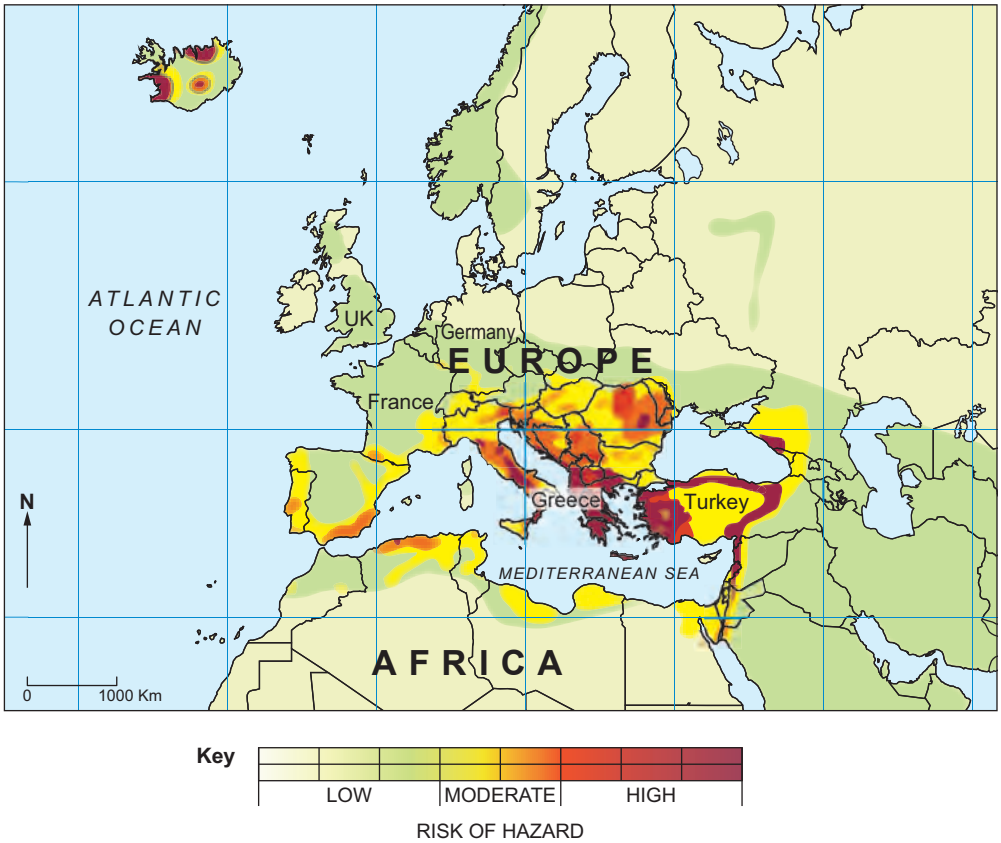

(a) Study the map below.

Earthquake hazard risk in Europe and North Africa

Describe the distribution of areas that are at a high risk of earthquake activity across Europe. Use map evidence only. [3]

.....

.....

.....

.....

.....

www.xtrapapers.com

Examiner only

(b)

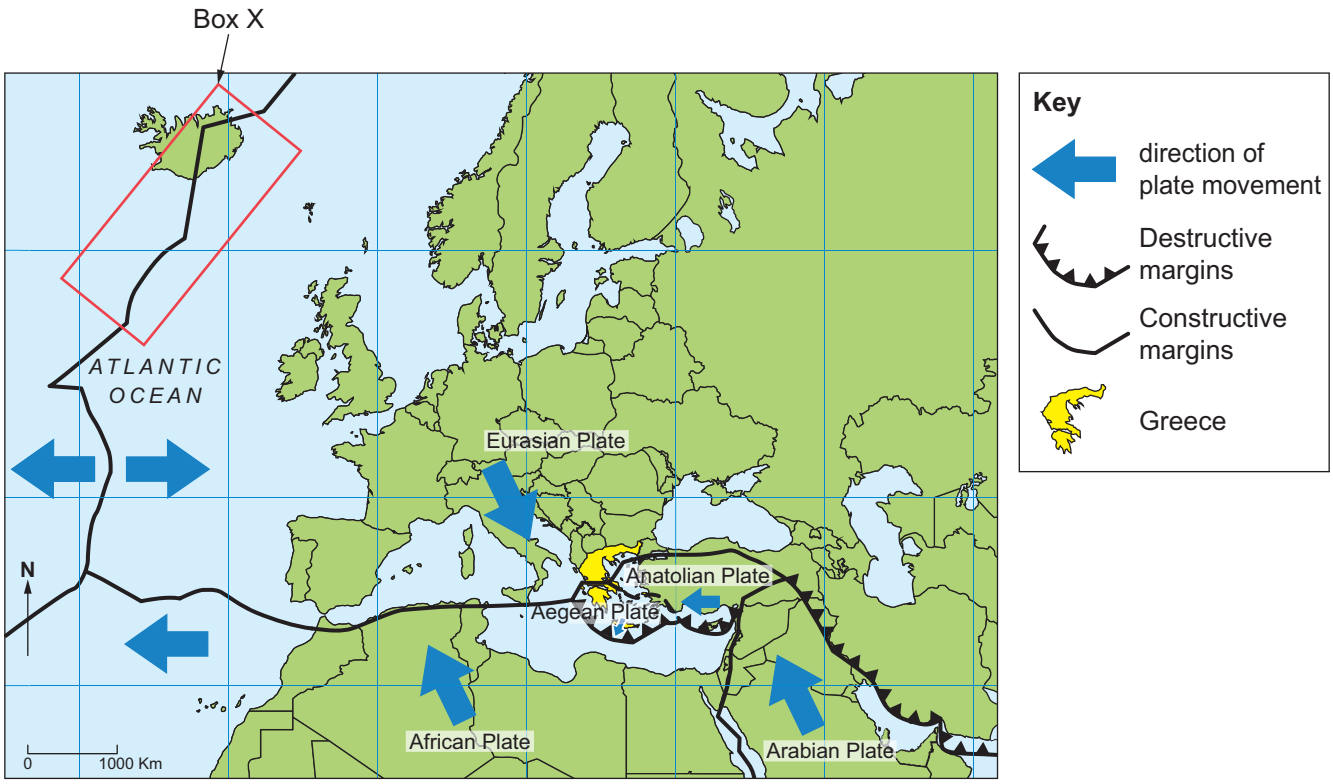

Study the map below.

Tectonic plates

(i) Describe the formation of **one** landform found along plate margins such as the one seen in box X on the map. [3]

Landform: .....

.....

.....

.....

.....

(ii) Explain why the risk of earthquakes is high in Greece. Use evidence from the map to help you. [3]

.....

.....

.....

.....

.....

4231 020007

www.xtrapapers.com

Examiner only

(c) Explain why damage and loss of life from earthquakes is often less in countries with higher levels of development. [6]
Use one or more examples to help your answer.

.....

.....

.....

.....

.....

.....

.....

.....

.....

.....

.....

.....

.....

.....

.....

.....

.....

.....

www.xtrapapers.com

4231
020009

BLANK PAGE

www.xtrapapers.com

Examiner only

Theme 4 – Changing Populations

4.

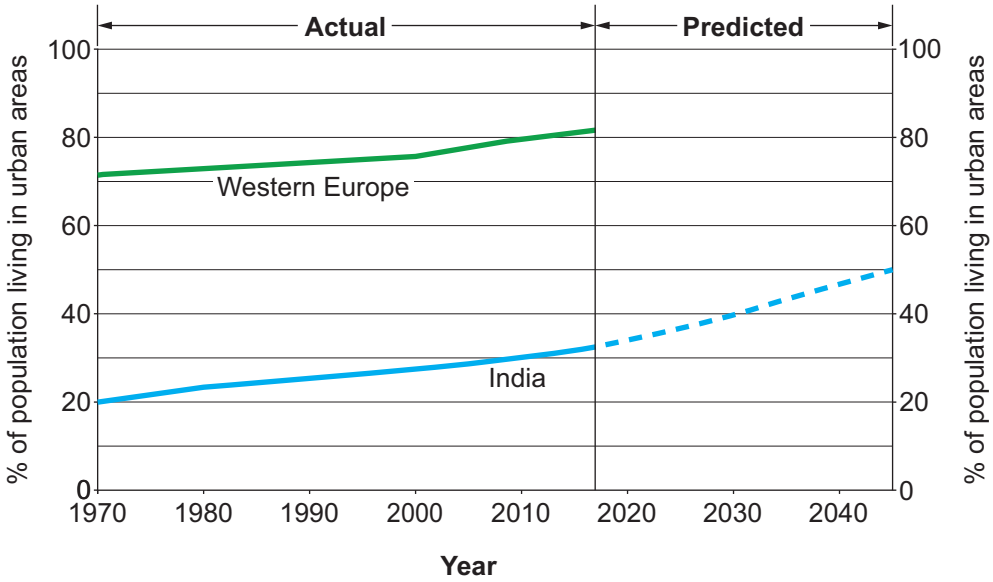

(a) Study the graph below.

Population living in urban areas

(i) Give the percentage of the population that live in urban areas in Western Europe in 2017. [1]

..... %

(ii) Calculate the predicted increase in the percentage of the population living in urban areas in India between 2017 and 2040. [1]

.....

(iii) What name is given to the process by which people move from one place to another, often in search of work or a better standard of living? [1]

.....

www.xtrapapers.com

Examiner only

(b)

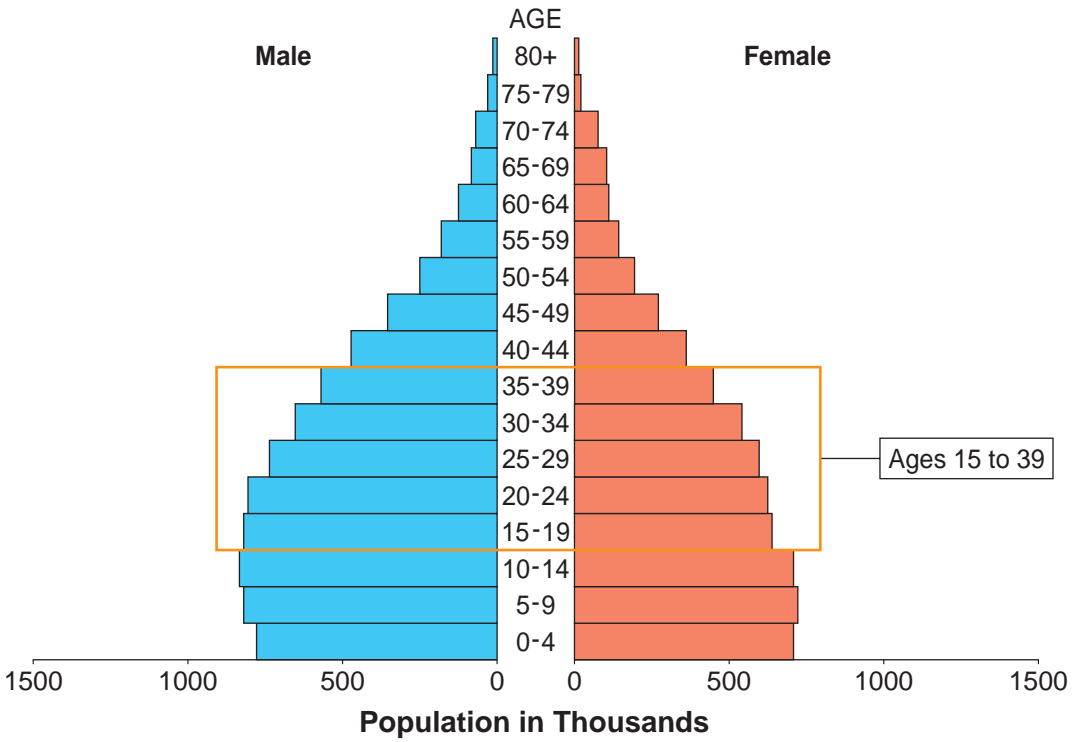

Study the population pyramid below. It shows Delhi which is an urban area in India, South Asia.

Population pyramid for Delhi

(i) Describe the main features of the structure of Delhi's population. [3]

.....

.....

.....

.....

.....

(ii) Suggest reasons which would explain the structure of this pyramid between the ages of 15 and 39. [3]

.....

.....

.....

.....

.....

4231 020011

www.xtrapapers.com

Examiner only

(c) Explain why birth rates vary in different parts of the world. In your answer you must refer to Western Europe, South Asia and sub-Saharan Africa. [6]

www.xtrapapers.com

Examiner only

Theme 5 – Globalisation

5.

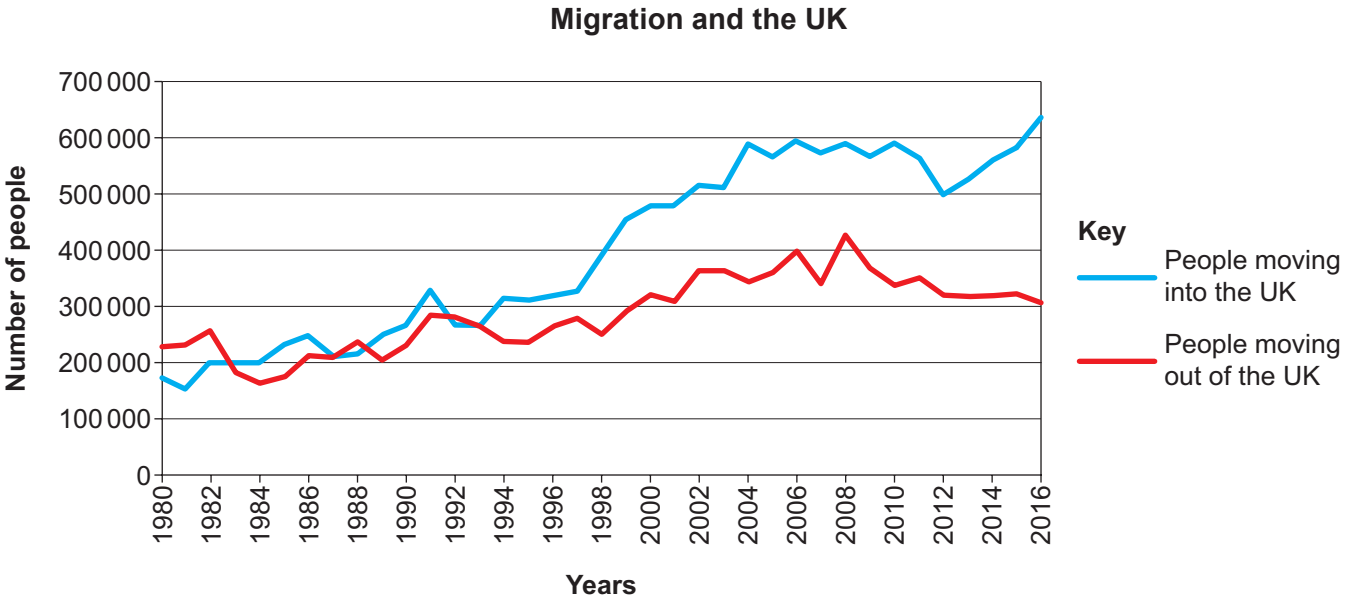

(a) Study the graph below.

(i) Describe the trend of migration **into** the UK since 1980. [2]

.....

.....

.....

(ii) Explain why greater interdependence between countries has encouraged migration. [3]

.....

.....

.....

.....

.....

www.xtrapapers.com

Examiner only

(b)

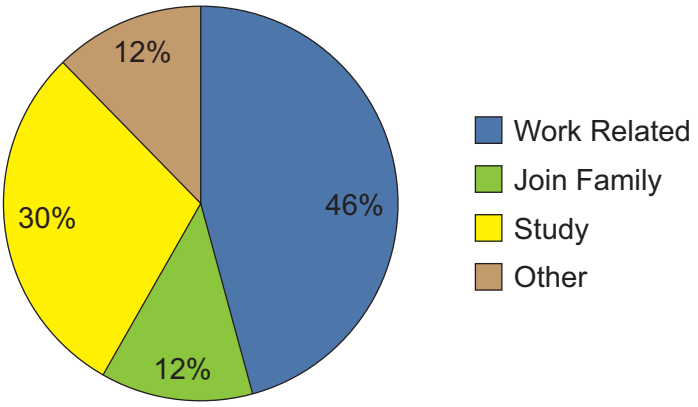

Study the pie chart below.

Reasons for migration to the UK

Describe the economic benefits of migration for the UK. Use evidence from the pie chart in your answer. [4]

.....

.....

.....

.....

.....

.....

.....

www.xtrapapers.com

Examiner only

(c) China and India are examples of Newly Industrialised Countries (NICs). Have people living in NICs benefitted from globalisation? [6]
Use evidence from one NIC you have studied.

www.xtrapapers.com

Examiner only

Theme 6 – Development

6.

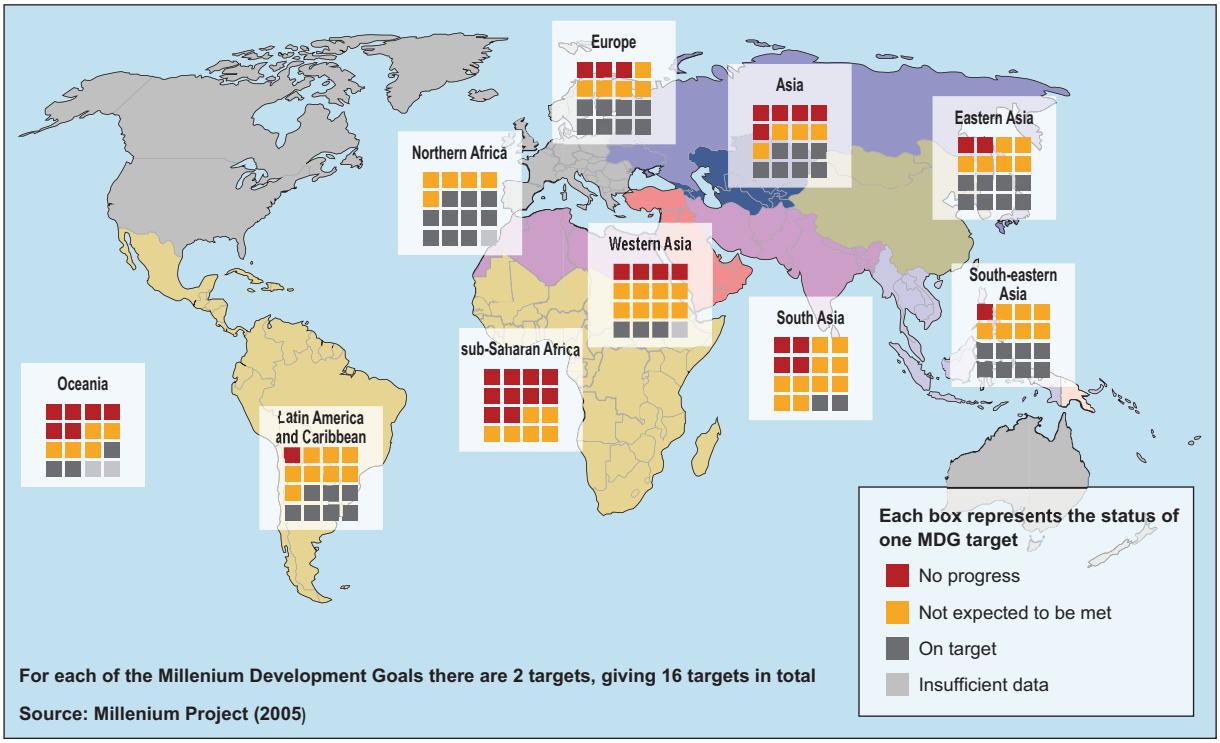

(a) There are 8 Millennium Development Goals (MDGs). Each has two targets. Progress towards meeting these targets is shown in the map below.

Trends towards meeting MDG targets

For each of the Millenium Development Goals there are 2 targets, giving 16 targets in total

Source: Millenium Project (2005)

(i) In Europe how many of the 16 targets are on target? Use map evidence only. [1]

.....

(ii) Use the map to compare the progress made by South Asia and sub-Saharan Africa. [2]

.....

.....

.....

www.xtrapapers.com

Examiner only

(b)

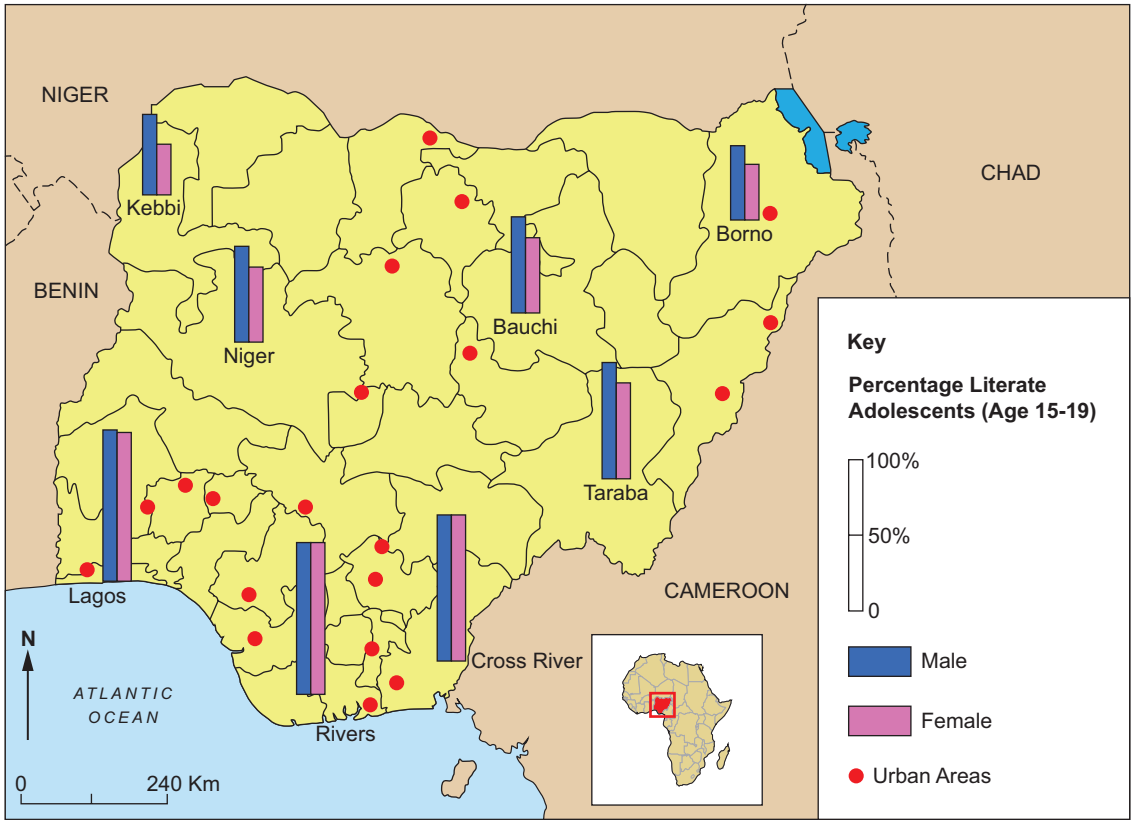

Nigeria is a country in sub-Saharan Africa. Study the map below.

Literacy of 15 to 19 year olds in Nigeria

(i) Describe the pattern of literacy in Nigeria. [4]

.....

.....

.....

.....

.....

(ii) Suggest **one** reason to explain the pattern you have described. [2]

.....

.....

.....

www.xtrapapers.com

Examiner only

(c) There are often differences in development within a country. For **one** country that you have studied describe the regional patterns of development within it.
You must draw a labelled map to help your answer. [6]

END OF PAPER

www.xtrapapers.com

BLANK PAGE

www.xtrapapers.com

Examiner only

For continuation only.

www.xtrapapers.com

Examiner only

www.xtrapapers.com

BLANK PAGE

www.xtrapapers.com

BLANK PAGE

www.xtrapapers.com

OS Landranger® (1:50 000 scale)
Map symbols

ROADS AND PATHS

Not necessarily rights of way

Junction number
Service area
Elevated
M1
Motorway (dual carriageway)
Motorway under construction
Unfenced
Footbridge
A 470
Dual carriageway
Primary Route
A 493
Main road
Primary Route / Main road under construction
B 4518
Secondary road
A 855
Bridge
B 885
Narrow road with passing places
Road generally more than 4m wide
Road generally less than 4m wide
Path / Other road, drive or track
Gradient: 20% (1 in 5) and steeper, 14% (1 in 7) to 20% (1 in 5)
Gates / Road Tunnel
Ferry P
Ferry V
Ferry (passenger) / Ferry (vehicle)

RAILWAYS

Track multiple or single
Track under construction
Siding
Tunnel
Light rapid transit system, narrow gauge or tramway
Bridges / Footbridge
LC
Level crossing
Viaduct
Station, (a) principal
Light rapid transit system station

PUBLIC RIGHTS OF WAY

Footpath
Bridleway
Road used as a public path
Byway open to all traffic

The symbols show the defined route so far as the scale of mapping will allow. Rights of way are not shown on maps of Scotland.

The representation on this map of any other road, track or path is no evidence of the existence of a right of way

Danger Area — Firing and Test Ranges in the area. Danger! Observe warning notices.

OTHER PUBLIC ACCESS

Other route with public access (not normally shown in urban areas). Alignments are based on the best information available. These routes are not shown on maps of Scotland.
National Trail, European Long Distance Route, Long Distance Route, selected Recreational Routes
National/Regional Cycle Network
Surfaced cycle route
National/Regional Cycle Network number

WATER FEATURES

Marsh or salting
Towpath
Lock
Slopes
Cliff
Shingle
Aqueduct
Canal
Ford
Beacon
Flat rock
Lighthouse (in use)
Weir
Normal tidal limit
Sand Dunes
Lighthouse (disused)
Lake
Footbridge
Bridge
Low water mark
Mud
High water mark
Canal (dry)

HEIGHTS

1 metre = 3·2808 feet

Contours are at 10 metres vertical interval
·144 — Heights are to the nearest metre above mean sea level

Heights shown close to a triangulation pillar refer to the ground at the base of the pillar and not necessarily to the summit.

ROCK FEATURES

Outcrop
Cliff
Scree

LAND FEATURES

Electricity transmission line (pylons shown at standard spacing)
Pipe line (arrow indicates direction of flow)
ruin
Buildings
Public building (selected)
Bus or coach station
Place of worship: with tower; with spire, minaret or dome; without such additions
Chimney or tower
Glass structure
Heliport
Triangulation pillar
Mast
Wind pump / wind generator
Windmill with or without sails
Graticule intersection at 5' intervals
Cutting / embankment
Quarry
Spoil heap, refuse tip or dump
Coniferous wood
Non-coniferous wood
Mixed wood
Orchard / Park or ornamental ground
Forestry Commission access land
National Trust-always open
National Trust-limited access, observe local signs
National Trust for Scotland

BOUNDARIES

National
District
County, Unitary Authority, Metropolitan District or London Borough
National Park

ANTIQUITIES

Site of monument
Stone monument
Battlefield (with date)
Visible earthwork
VILLA Roman
Castle Non-Roman

TOURIST INFORMATION

Camp site
Caravan site
Garden
Golf course or links
Information centre, all year / seasonal
Nature reserve
Parking, Park and ride, all year / seasonal
Picnic site
Selected places of tourist interest
Telephone, public / motoring organisation
Viewpoint
Visitor centre
Walks / Trails
Youth hostel

ABBREVIATIONS

CG	Coastguard	P	Post office
CH	Clubhouse	PC	Public convenience (in rural areas)
MP	Milepost	PH	Public house
MS	Milestone	TH	Town Hall, Guildhall or equivalent