www.xtrapapers.com

Surname	Centre Number	Candidate Number
Other Names		0

wjec cbac

GCSE

4232/01

S17-4232-01

GEOGRAPHY

(Specification A)
FOUNDATION TIER
UNIT 2: Options Geography

TUESDAY, 6 JUNE 2017 – AFTERNOON

1 hour 15 minutes

	For Examiner's use only					
	Theme	**Max Mark**	**Mark /20**	**SPaG**	**SPaG mark/4**	**Total /24**
Section A	**7.**	**20**		**4**		
	8.	**20**		**4**		
	9.	**20**		**4**		
Section B	**10.**	**20**		**4**		
	11.	**20**		**4**		
	12.	**20**		**4**		
					Overall Total	**/72**

4232 010001

INSTRUCTIONS TO CANDIDATES

Use black ink or black ball-point pen.

Write your name, centre number and candidate number in the spaces at the top of this page.

Answer **one** question from Section A, **one** from Section B and **one other**.

Answer **no more** than **three** questions.

Write your answers in the spaces provided in this booklet. Where the space is not sufficient for your answer, continue the answer at the back of the booklet, taking care to number the continuation correctly.

INFORMATION FOR CANDIDATES

The number of marks is given in brackets at the end of each question or part-question.

You are reminded that assessment will take into account the quality of written communication used in your answers that involve extended writing.

In addition, your ability to spell, punctuate and use grammar accurately will be assessed in your answer to the last sub-question of each theme.

© WJEC CBAC Ltd.

www.xtrapapers.com

Examiner only

SECTION A – PHYSICAL OPTIONS

Answer at least **one** *question from this section, but no more than* **two**.

Theme 7 – Our Changing Coastline

1.

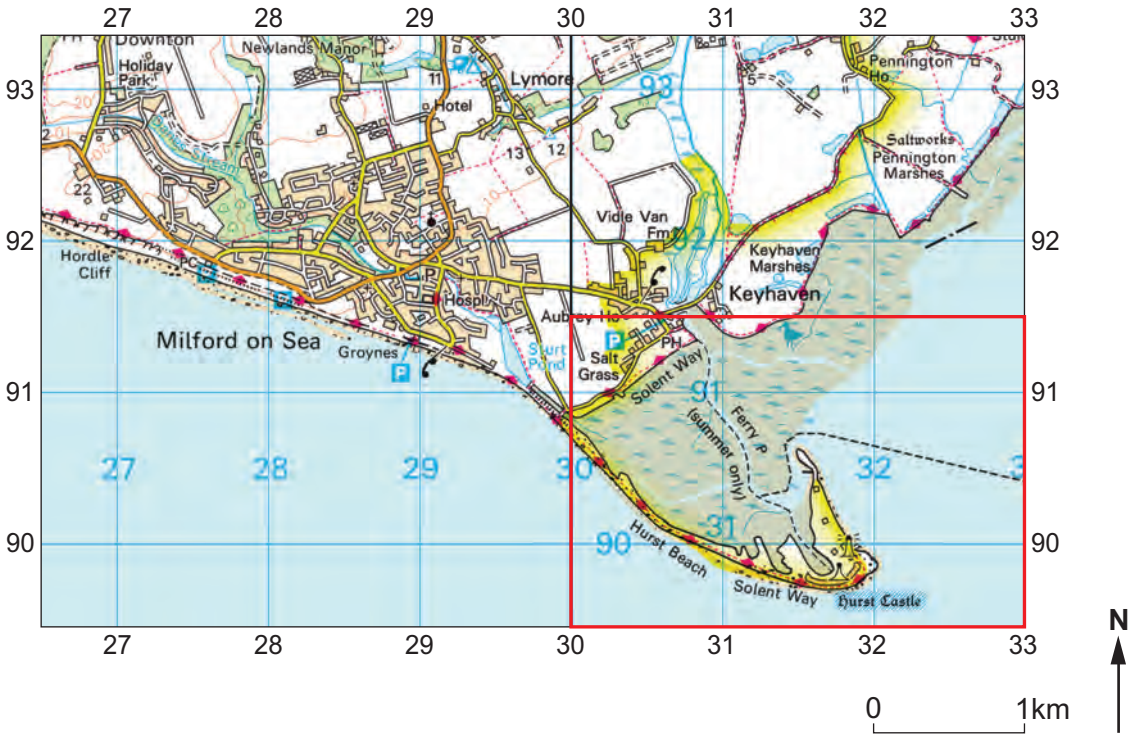

(a) Study the area outlined by the red box on the OS map extract below.
It shows Hurst Castle spit on the south coast of England.

A full key appears on page 32.

OS map at a scale of 1:50 000.

(i) In which grid square is Hurst Castle?
Underline the correct answer below. [1]

3189 3090 8931

(ii) Hurst Castle is sited at one end of the spit.
Use the map **only** to identify **two** other landforms along this coastline. [2]

.....

.....

www.xtrapapers.com

Examiner only

(b)

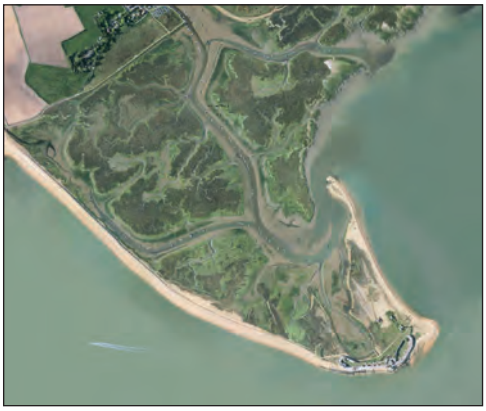

Study the aerial photograph below and the area outlined on the OS map.

(i) Use the photograph and the OS map to describe the shape of the spit. [3]

.....

.....

.....

.....

.....

(ii) Explain why deposition has occurred along this stretch of coast.
Add information to the aerial photograph to help your explanation. [4]

.....

.....

.....

.....

.....

.....

.....

.....

4232 010003

www.xtrapapers.com

Examiner only

(c) Sea levels are changing. This is largely due to climate change.

(i) Complete the paragraph below using words from the text box. [4]

falling	*Australia*	*contract*	*Asia*	*expand*	*lakes*
mountains	*Antarctica*	*ice sheets*	*rising*	*constant*	*decrease*

Sea levels are ..... . Higher temperatures cause sea water to ..... slightly in volume, and the ..... that cover vast parts of ..... and Greenland are disappearing.

(ii) Describe how sea level change may affect people **in the future** in different parts of the world. [6+4]

Marks for spelling and punctuation and the accurate use of grammar are allocated to this question.

6	4

.....

.....

.....

.....

.....

.....

.....

.....

.....

.....

.....

.....

.....

.....

.....

End of Theme 7 question

www.xtrapapers.com

4232
010005

BLANK PAGE

www.xtrapapers.com

Examiner only

Theme 8 – Weather and Climate

2.

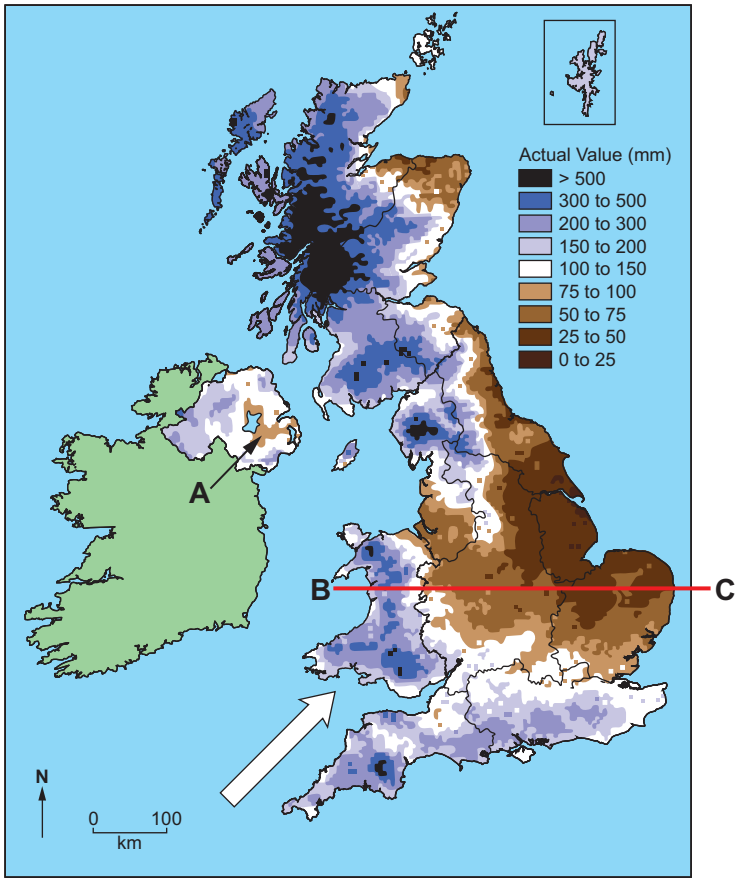

(a) Study the map below. It shows the amount of rainfall experienced in the UK in December 2013.

(i) Give the amount of rainfall experienced at place A on the map. [1]

.....

(ii) Describe the pattern of rainfall from west to east along the line B-C. [2]

.....

.....

.....

.....

www.xtrapapers.com

Examiner only

(iii) The white arrow on the map shows the direction of movement of one air mass that affects the UK.
Describe the main characteristics of this air mass. [3]

.....

.....

.....

.....

.....

(b)

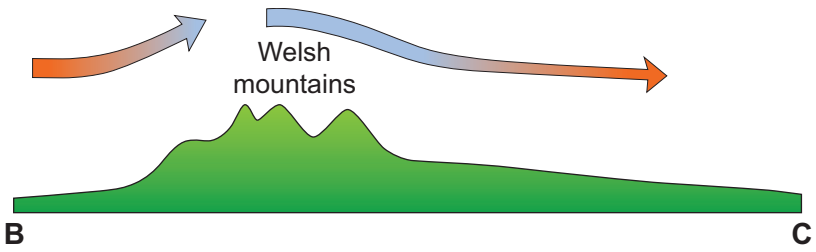

Study the diagram below.

Explain why the Welsh mountains have high amounts of relief rainfall.
Add information to the diagram to help your explanation. [4]

.....

.....

.....

.....

.....

.....

.....

.....

4232
010007

www.xtrapapers.com

Examiner only

(c) Air masses and altitude are two factors which affect the weather and climate of the UK. Four other factors are listed below.

A *Aspect* **B** *Latitude* **C** *Distance from the sea* **D** *Depressions*

Match the factors above to the correct statements below. There are **two** incorrect statements. [4]

Factor	**Statement**
	The south west of the UK is kept warmer in winter by a warm ocean current.
	Low pressure systems bring strong winds and rain to the UK.
	Low pressure systems bring calm and dry conditions to the UK.
	On average northern Scotland is colder than southern England.
	South facing slopes are usually warmer than north facing slopes in the winter.
	The south west of the UK is kept cooler in winter by a cool ocean current.

(d) Describe how the weather associated with high pressure can become a hazard for people living in the UK. [6+4]

Marks for spelling and punctuation and the accurate use of grammar are allocated to this question.

6	4

.....

.....

.....

.....

.....

.....

.....

.....

.....

.....

.....

www.xtrapapers.com

Examiner only

.....

.....

.....

.....

End of Theme 8 question

4232 010009

www.xtrapapers.com

Examiner only

Theme 9 – Living Things

3.

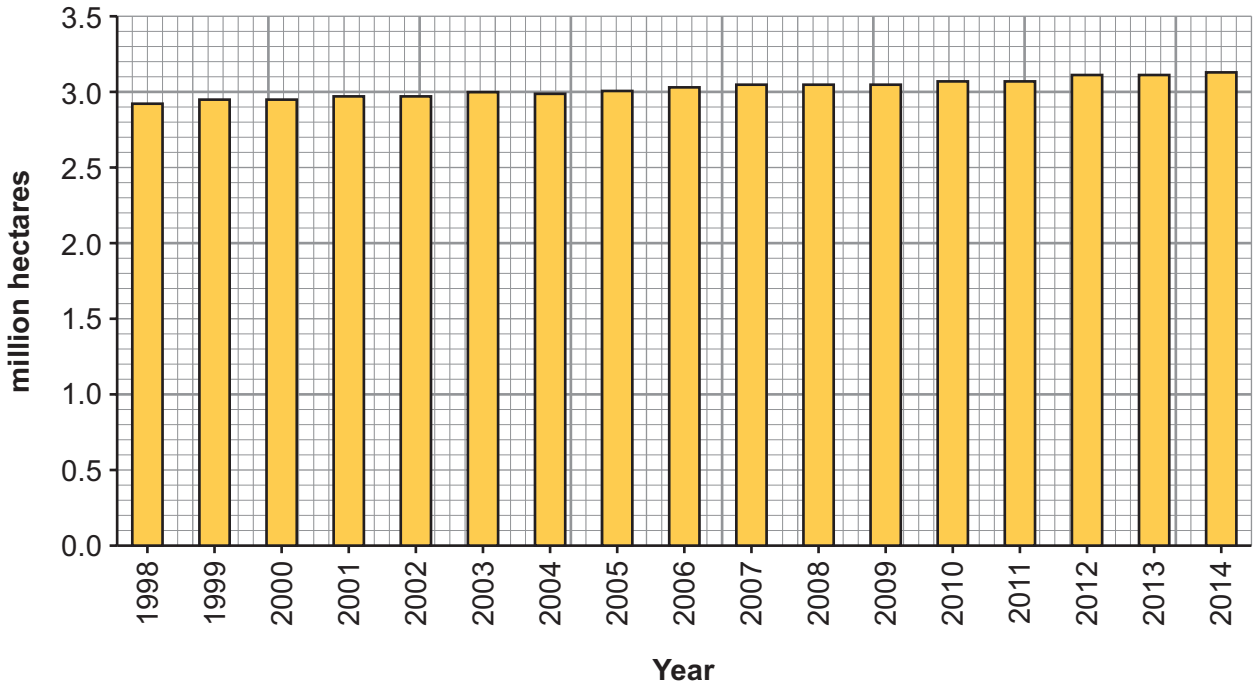

(a) Study the graph below. It shows changes in the amount of forests in the UK.

(i) How many million hectares of forests were there in 2013? [1]

..... million

(ii) Describe the trend shown between 1998 and 2014. [2]

.....

.....

.....

www.xtrapapers.com

Examiner only

(b)

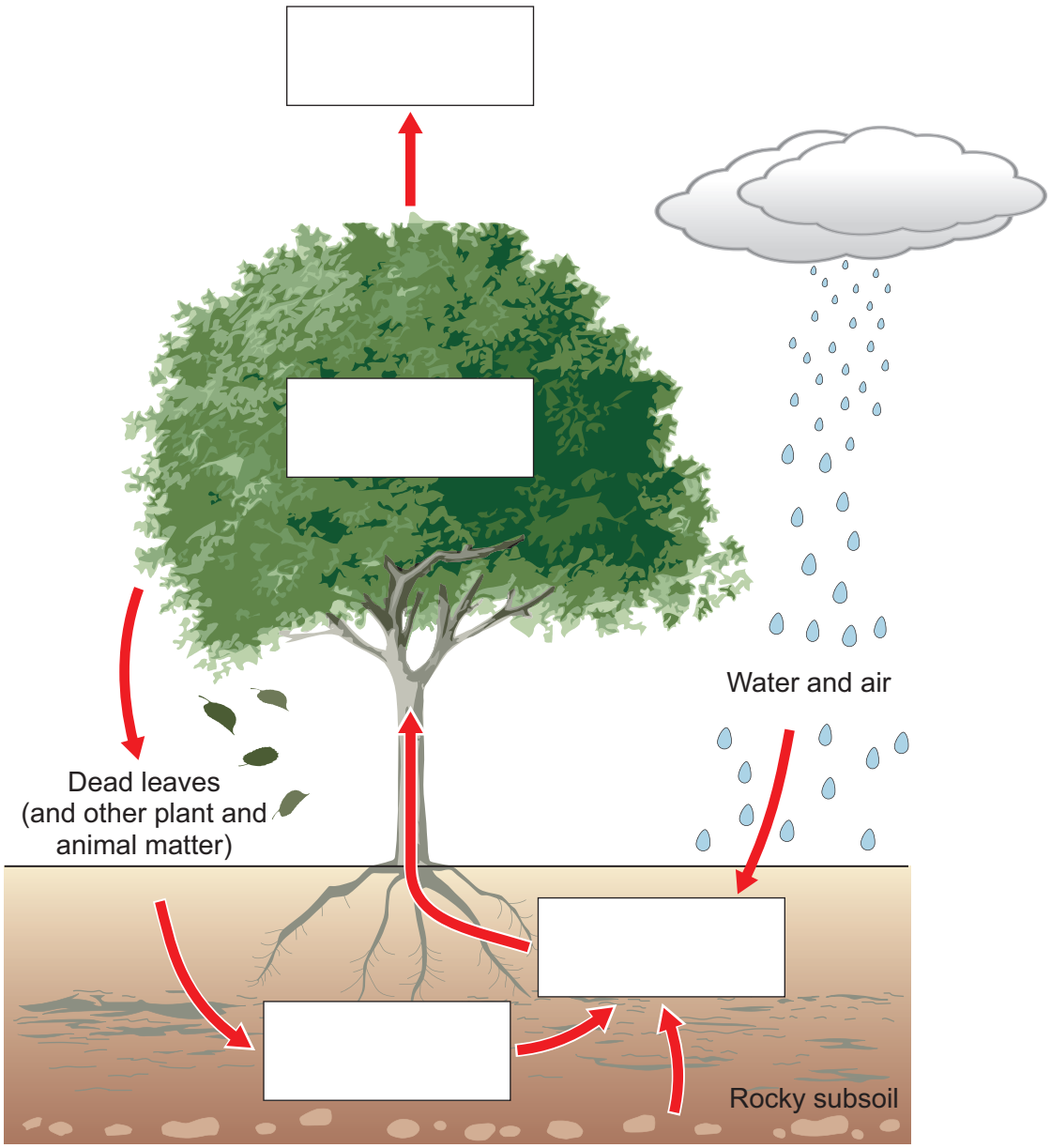

Study the diagram below which shows the nutrient cycle in a woodland ecosystem.

(i) Use the diagram to describe how nutrients are stored in this ecosystem. [3]

.....

.....

.....

.....

.....

(ii) Add the following labels to the correct boxes on the diagram. [4]

A *Evapo-transpiration* **B** *Nutrients absorbed* **C** *Photosynthesis*
D *Decomposers break down organic matter*

4232 010011

www.xtrapapers.com

Examiner only

(c)

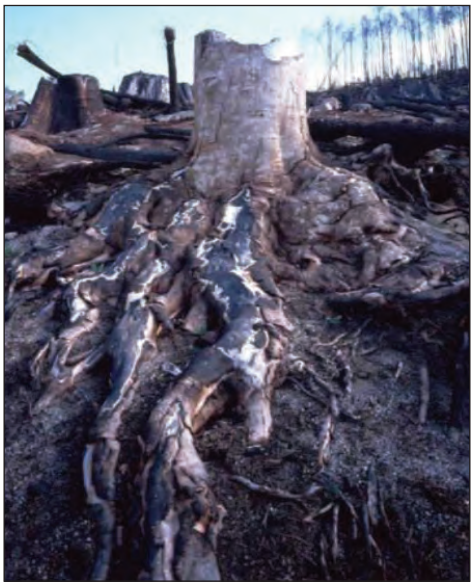

Study the photograph below.

(i) Suggest why deforestation has negative effects on the physical environment. Add information to the photograph to help your explanation. [4]

.....

.....

.....

.....

.....

.....

.....

.....

www.xtrapapers.com

Examiner only

(ii) What are the local **and** global effects on people of damage to ecosystems? Use one or more examples to help your answer. [6+4]

Marks for spelling and punctuation and the accurate use of grammar are allocated to this question.

6	4

.....

.....

.....

.....

.....

.....

.....

.....

.....

.....

.....

.....

.....

.....

.....

End of Theme 9 question

4232 010013

www.xtrapapers.com

Examiner only

SECTION B – HUMAN OPTIONS

Answer at least **one** *question from this section, but no more than* **two**.

Theme 10 – Tourism

4.

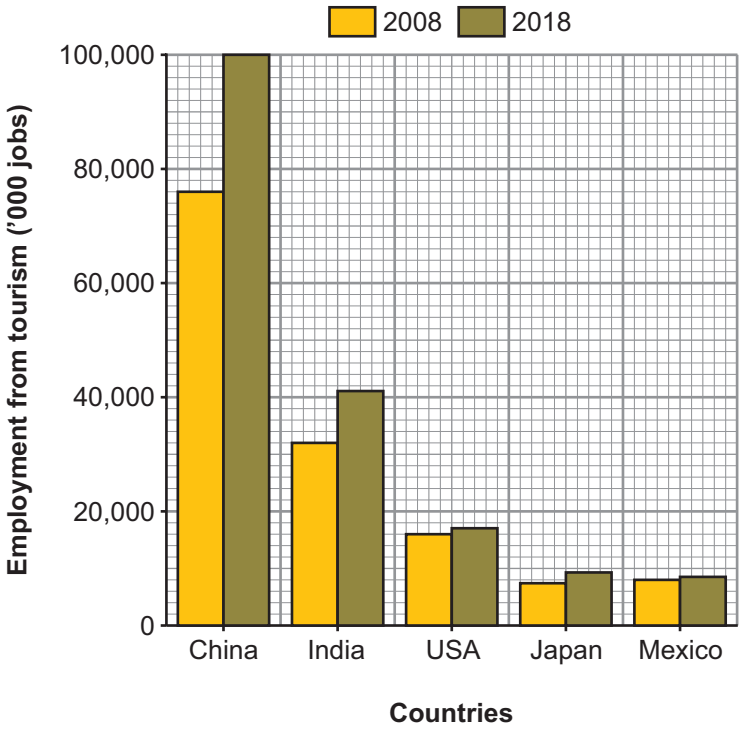

(a) Study the graph below. It shows employment from tourism.

(i) Which country is expected to have the least change between 2008 and 2018? [1]

.....

(ii) Describe the changes shown on the graph. [2]

.....

.....

.....

(iii) Employment in tourism brings more income.
Suggest ways in which more income benefits an area which relies on tourism. [3]

.....

.....

.....

.....

.....

www.xtrapapers.com

Examiner only

(b) Study the photographs below which show a tourist resort in Spain, before and after tourist development.

Early 1960s

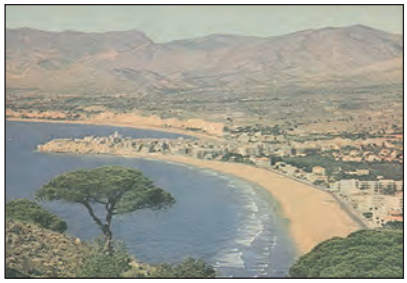

Present Day

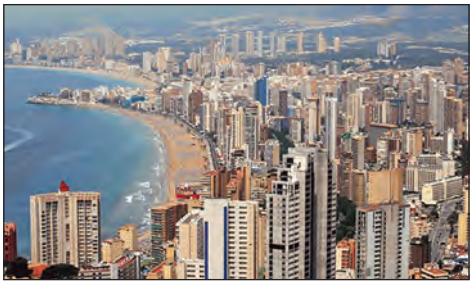

4232 010015

Explain why tourism can have negative effects on this environment.
Add information to the photographs to help your explanation. [4]

.....

.....

.....

.....

.....

.....

.....

.....

www.xtrapapers.com

Examiner only

(c) Both physical and human factors attract people to holiday destinations.

(i) List **four physical** factors that attract people to a holiday destination you have studied. [4]

Name of destination: .....

Factor 1 .....

.....

Factor 2 .....

.....

Factor 3 .....

.....

Factor 4 .....

.....

(ii) Describe how **human** factors have helped to ensure that **one** place you have studied continues to be an important holiday destination. [6+4]

Marks for spelling and punctuation and the accurate use of grammar are allocated to this question.

6	4

.....

.....

.....

.....

.....

.....

.....

.....

.....

.....

.....

www.xtrapapers.com

Examiner only

.....

.....

.....

.....

End of Theme 10 question

www.xtrapapers.com

Examiner only

Theme 11 – Retail and Urban Change

5.

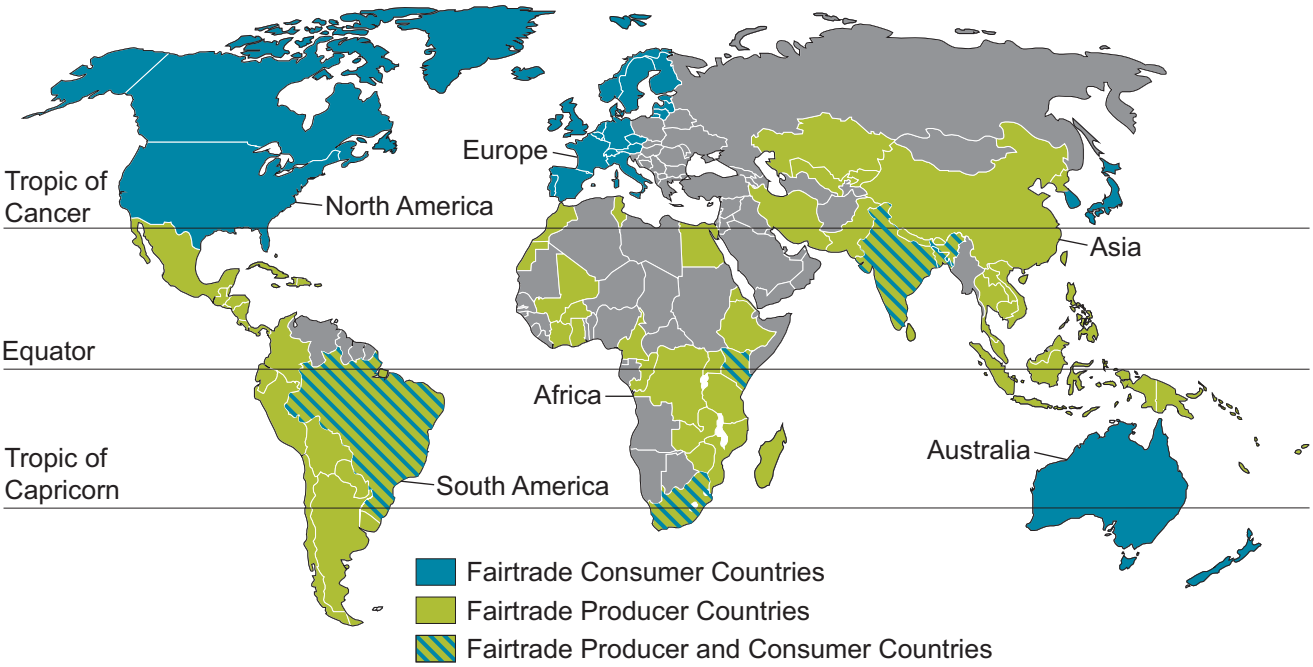

(a) The Fairtrade organisation aims to guarantee that farmers get a fair price for their produce. Study the map below. It shows the location of Fairtrade 'producer' and 'consumer' countries.

(i) Which of the following continents has only Fairtrade 'consumer' countries? Underline the correct answer below. [1]

Asia *Africa* *Europe*

(ii) Describe the distribution of Fair Trade 'producer' countries. [2]

.....

.....

.....

.....

www.xtrapapers.com

Examiner only

(b) Study the photographs below.

A large banana plantation

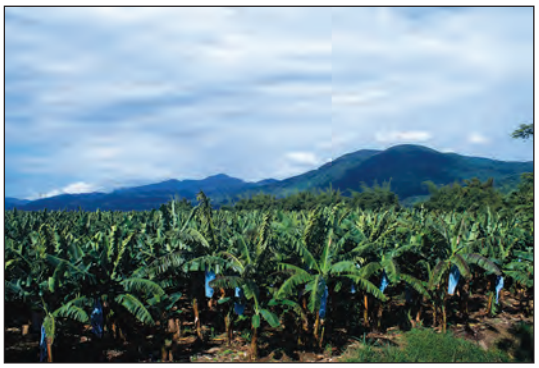

Packing the bananas for export

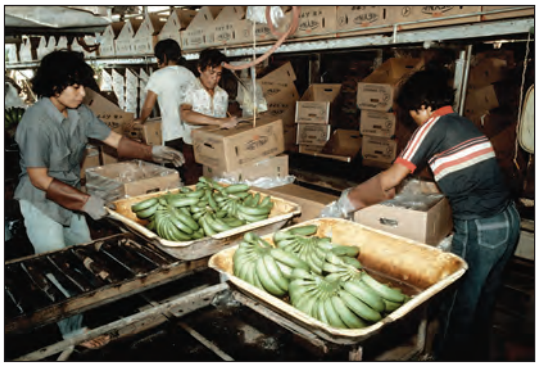

(i) Explain why activities shown in **one** of the photographs may lead to environmental problems.
Add information to your chosen photograph to help your explanation. [3]

.....

.....

.....

.....

.....

www.xtrapapers.com

Examiner only

(ii)

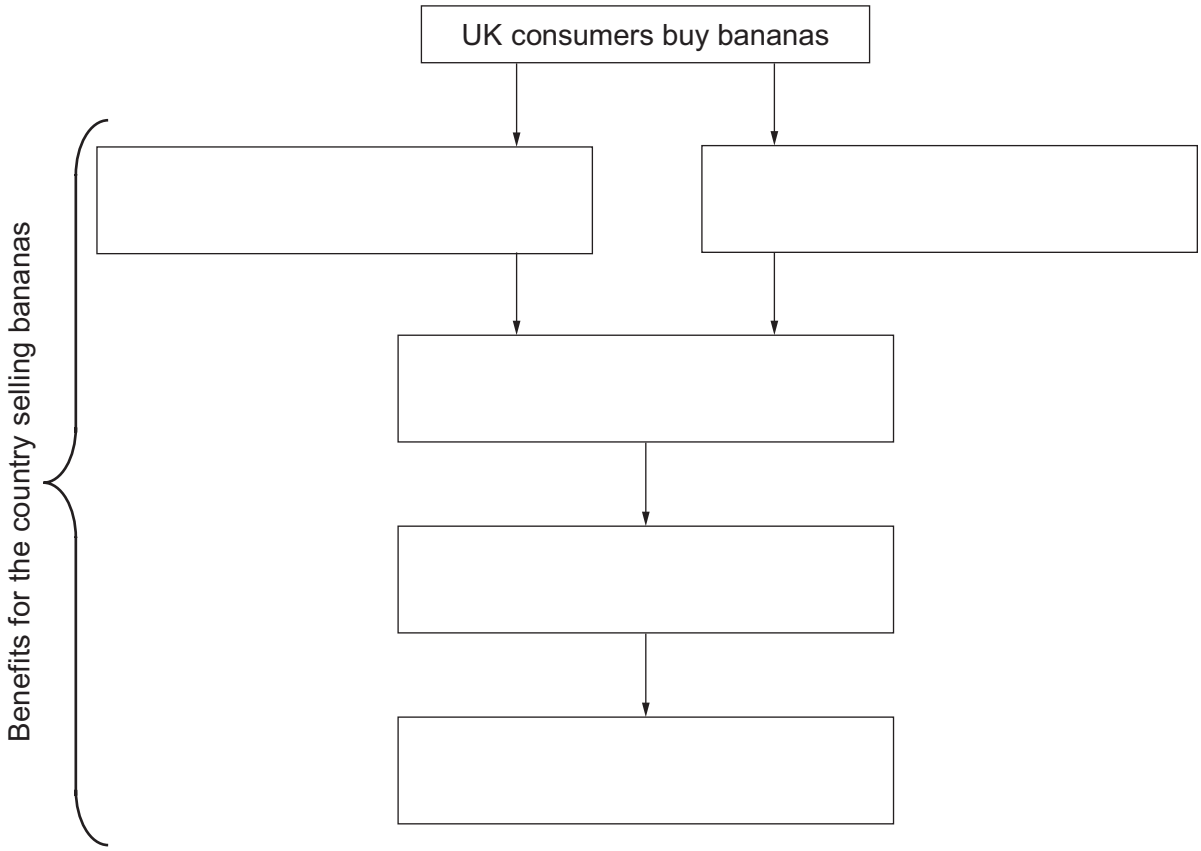

UK consumers buy these bananas, which results in benefits for the countries that sell them.
Insert the following statements in the correct order in the diagram below. [4]

A *regular wages* **B** *money is spent on education and health*

C *workers pay taxes to the Government* **D** *life expectancy improves*

E *many permanent jobs are created*

www.xtrapapers.com

Examiner only

(c)

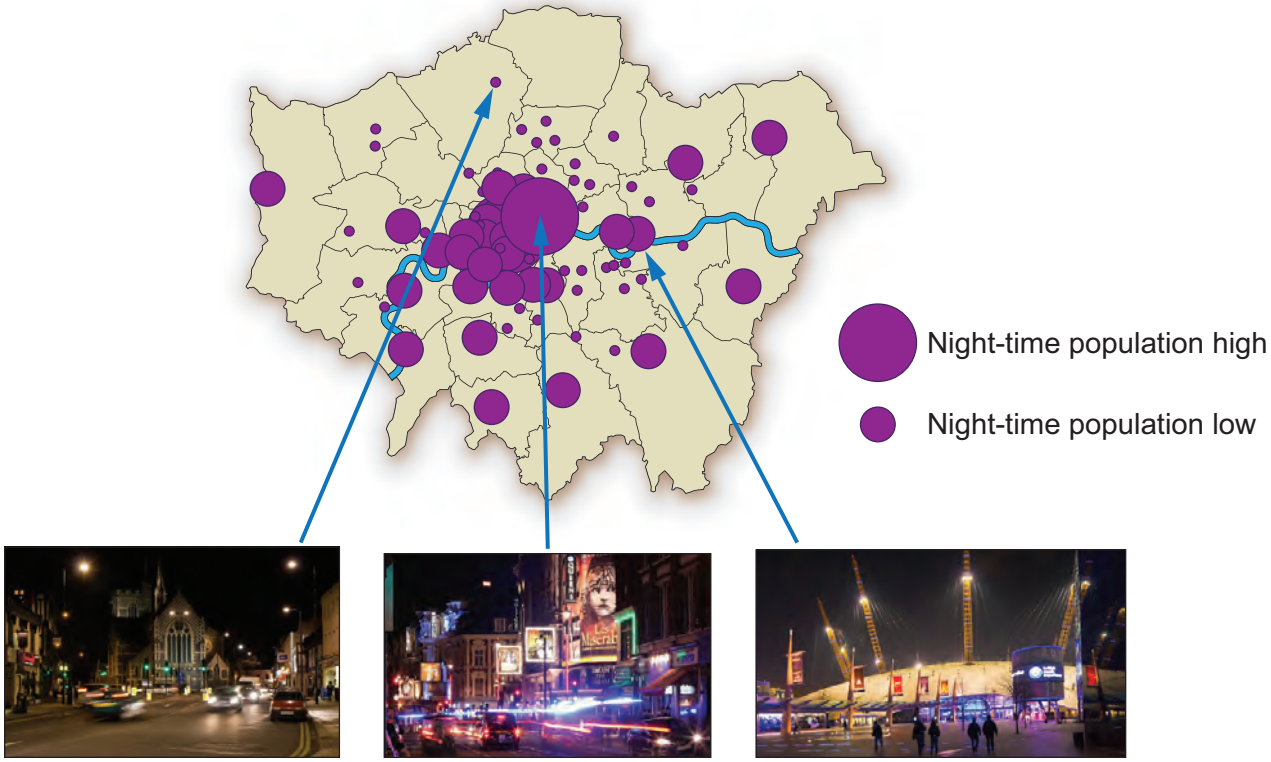

London has a large number of locations that attract visitors.
Study the resource below which shows the number of visitors to different locations in London at night time.

Barnet High Street West End Greenwich 02 Arena

Suggest reasons for the pattern shown on the map. [4]

.....

.....

.....

.....

.....

.....

.....

.....

www.xtrapapers.com

Examiner only

6	4

(d) Describe the pattern of retailing in any **one** town or city you have studied. [6+4]

Marks for spelling and punctuation and the accurate use of grammar are allocated to this question.

.....

.....

.....

.....

.....

.....

.....

.....

.....

.....

.....

.....

.....

.....

.....

End of Theme 11 question

www.xtrapapers.com

BLANK PAGE

www.xtrapapers.com

Examiner only

Theme 12 – Economic Change and Wales

6. *(a)* Study the table below.

Changes in employment by sector in Wales

Industry sector	Actual (2000-2010)	Predicted (2010-2020)
Primary	–1.6 %	0.7 %
Secondary	–4.3 %	–0.4 %
Construction	1.0 %	1.4 %
Public sector	1.6 %	–0.1 %

(i) Which sector of employment had the biggest change during 2000-2010? [1]

.....

(ii) Describe the actual and predicted trend for the primary sector. [2]

.....

.....

.....

(iii) The secondary sector is also known as the manufacturing sector.
Suggest reasons for the changes shown in the secondary sector during 2000-2010. [3]

.....

.....

.....

.....

.....

www.xtrapapers.com

Examiner only

(iv) Match the following terms to the correct definitions below. **Two** definitions are incorrect. [4]

A *Primary sector* **B** *Tertiary sector* **C** *Public sector* **D** *Employment structure*

Term	Definition
	Produces raw materials such as timber or food crops
	People are employed by governments
	The number of people who are unemployed
	Provides services for people
	All the workers are self-employed
	The number of people working in the different sectors of the economy

www.xtrapapers.com

Examiner only

(b)

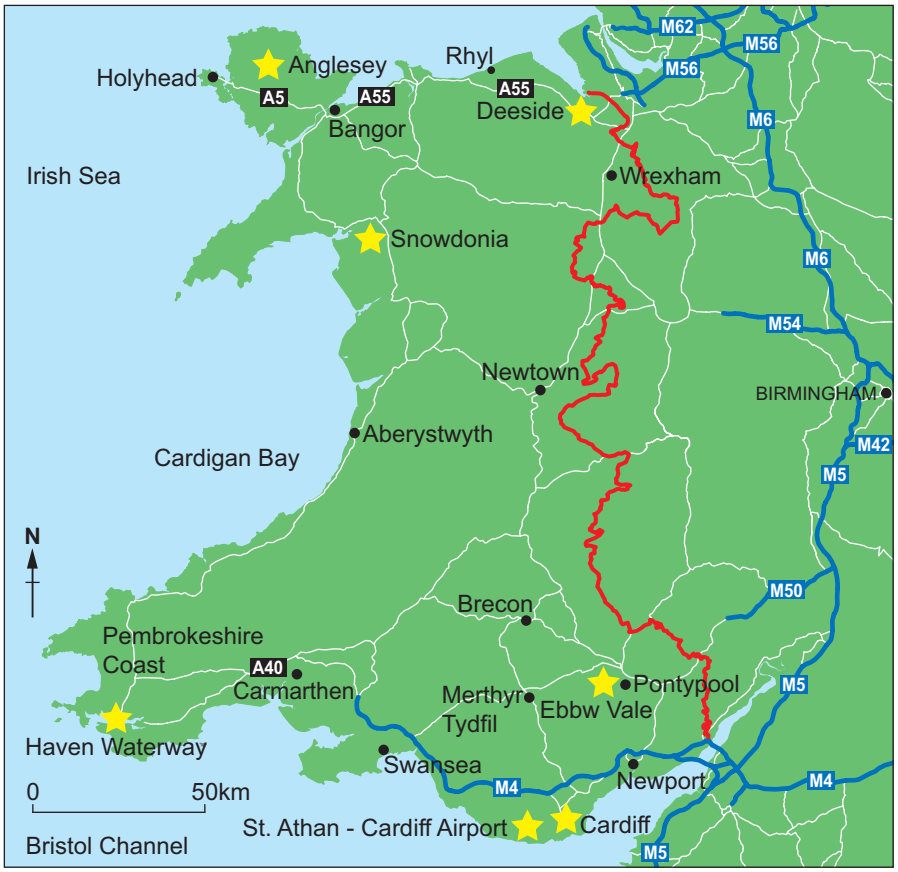

Enterprise Zones have been set up by the Welsh Government to attract new businesses. Study the map below.

Suggest reasons why **one** location on the map was chosen as an Enterprise Zone. [4]

Name of Enterprise Zone .....

Reasons .....

.....

.....

.....

.....

.....

www.xtrapapers.com

Examiner only

6	4

(c)

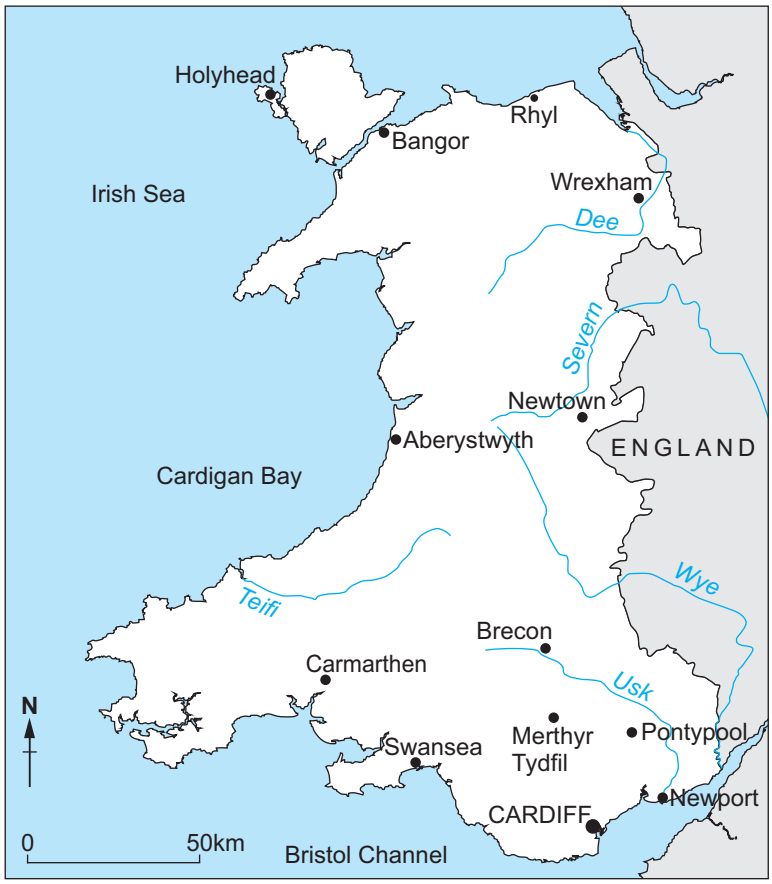

Describe how patterns of employment have changed in **one** area of Wales you have studied. Show its location on the outline of Wales below. [6+4]

Marks for spelling and punctuation and the accurate use of grammar are allocated to this question.

.....

.....

.....

.....

.....

.....

.....

.....

.....

.....

www.xtrapapers.com

Examiner only

.....

.....

.....

.....

.....

End of Theme 12 question

END OF PAPER

www.xtrapapers.com

Examiner only

For continuation only.

www.xtrapapers.com

BLANK PAGE

www.xtrapapers.com

BLANK PAGE

www.xtrapapers.com

OS Landranger® (1:50 000 scale)

Map symbols

ROADS AND PATHS

Not necessarily rights of way

Junction number
Service area
Elevated
M1
Motorway (dual carriageway)
Motorway under construction
Unfenced
Footbridge
A 470
Dual carriageway
Primary Route
A 493
Main road
Primary Route / Main road under construction
B 4518
Secondary road
A 855
Bridge
B 885
Narrow road with passing places
Road generally more than 4m wide
Road generally less than 4m wide
Path / Other road, drive or track
Gradient: 20% (1 in 5) and steeper, 14% (1 in 7) to 20% (1 in 5)
Gates / Road Tunnel
Ferry P
Ferry V
Ferry (passenger) / Ferry (vehicle)

RAILWAYS

Track multiple or single
Track under construction
Siding
Tunnel
Light rapid transit system, narrow gauge or tramway
Bridges / Footbridge
LC
Level crossing
Viaduct
a
Station, (a) principal
Light rapid transit system station

PUBLIC RIGHTS OF WAY

Footpath
Bridleway
Road used as a public path
Byway open to all traffic

The symbols show the defined route so far as the scale of mapping will allow. Rights of way are not shown on maps of Scotland.

The representation on this map of any other road, track or path is no evidence of the existence of a right of way

Danger Area — Firing and Test Ranges in the area. Danger! Observe warning notices.

OTHER PUBLIC ACCESS

Other route with public access (not normally shown in urban areas). Alignments are based on the best information available. These routes are not shown on maps of Scotland.
National Trail, European Long Distance Route, Long Distance Route, selected Recreational Routes
National/Regional Cycle Network
Surfaced cycle route
8
National/Regional Cycle Network number

WATER FEATURES

Marsh or salting
Towpath
Lock
Slopes
Cliff
Shingle
Aqueduct
Canal
Ford
Beacon
Flat rock
Lighthouse (in use)
Sand Dunes
Lighthouse (disused)
Weir
Normal tidal limit
Low water mark
Lake
Footbridge
Bridge
Mud
High water mark
Canal (dry)

HEIGHTS

1 metre = 3·2808 feet

Contours are at 10 metres vertical interval
·144 — Heights are to the nearest metre above mean sea level

Heights shown close to a triangulation pillar refer to the ground at the base of the pillar and not necessarily to the summit.

ROCK FEATURES

Outcrop
Cliff
Scree

LAND FEATURES

Electricity transmission line (pylons shown at standard spacing)
Pipe line (arrow indicates direction of flow)
ruin
Buildings
Public building (selected)
Bus or coach station
Place of worship: with tower; with spire, minaret or dome; without such additions
Chimney or tower
Glass structure
Heliport
Triangulation pillar
Mast
Wind pump / wind generator
Windmill with or without sails
Graticule intersection at 5' intervals
Cutting / embankment
Quarry
Spoil heap, refuse tip or dump
Coniferous wood
Non-coniferous wood
Mixed wood
Orchard / Park or ornamental ground
Forestry Commission access land
National Trust-always open
National Trust-limited access, observe local signs
National Trust for Scotland

BOUNDARIES

National
District
County, Unitary Authority, Metropolitan District or London Borough
National Park

ANTIQUITIES

Site of monument
Stone monument
Battlefield (with date)
Visible earthwork
VILLA Roman
Castle Non-Roman

TOURIST INFORMATION

Camp site
Caravan site
Garden
Golf course or links
Information centre, all year / seasonal
Nature reserve
P P&R P&R
Parking, Park and ride, all year / seasonal
Picnic site
Selected places of tourist interest
Telephone, public / motoring organisation
Viewpoint
V
Visitor centre
Walks / Trails
Youth hostel

ABBREVIATIONS

CG	Coastguard	P	Post office
CH	Clubhouse	PC	Public convenience (in rural areas)
MP	Milepost	PH	Public house
MS	Milestone	TH	Town Hall, Guildhall or equivalent